A Story of Units®

Eureka Math™

Grade 3 Module 1

Student File_A

Student Workbook

This file contains:

- G3-M1 Problem Sets
- G3-M1 Homework
- G3-M1 Templates[1]

[1]Note that not all lessons in this module include templates.

Published by the non-profit GREAT MINDS®.

Copyright © 2015 Great Minds. No part of this work may be reproduced, sold, or commercialized, in whole or in part, without written permission from Great Minds. Non-commercial use is licensed pursuant to a Creative Commons Attribution-NonCommercial-ShareAlike 4.0 license; for more information, go to http://greatminds.net/maps/math/copyright. "Great Minds" and "Eureka Math" are registered trademarks of Great Minds.

Printed in the U.S.A.
This book may be purchased from the publisher at eureka-math.org
10 9 8 7 6 5 4 3 2

G3-M1-SFA-1.3.1-05.2015

Name _____ Date _____

1.

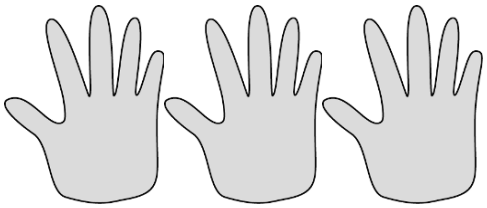

Fill in the blanks to make true statements.

a. 3 groups of five = _____

3 fives = _____

3 × 5 = _____

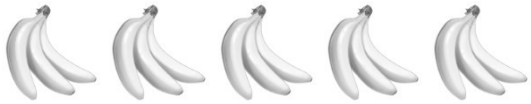

b. 3 + 3 + 3 + 3 + 3 = _____

5 groups of three = _____

5 × 3 = _____

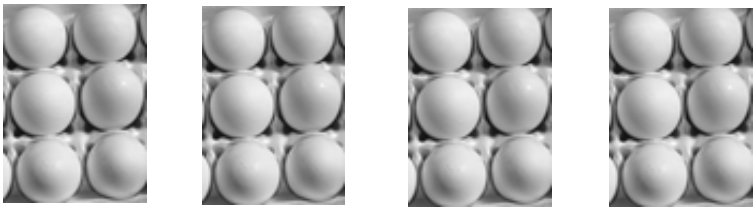

c. 6 + 6 + 6 + 6 = _____

_____ groups of six = _____

4 × _____ = _____

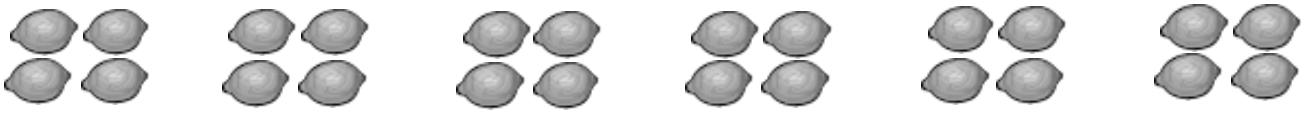

d. 4 +____ + ____ + ____ + ____ + ____ = _____

6 groups of _____ = _____

6 × _____ = _____

©2015 Great Minds. eureka-math.org

2.

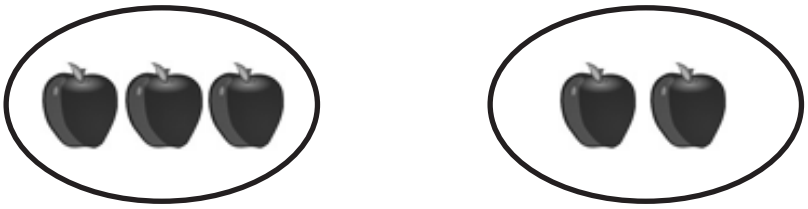

The picture below shows 2 groups of apples. Does the picture show 2×3? Explain why or why not.

3. Draw a picture to show $2 \times 3 = 6$.

4.

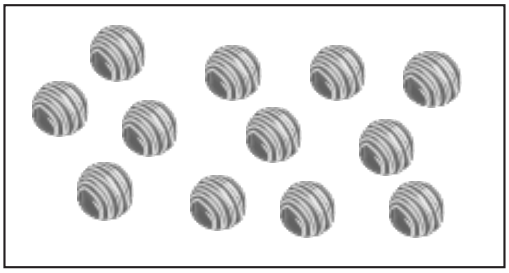

Caroline, Brian, and Marta share a box of chocolates. They each get the same amount. Circle the chocolates below to show 3 groups of 4. Then, write a repeated addition sentence and a multiplication sentence to represent the picture.

©2015 Great Minds. eureka-math.org

Name _____ Date _____

1.

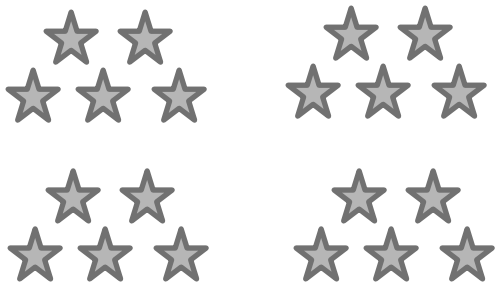

Fill in the blanks to make true statements.

a. 4 groups of five = _____

4 fives = _____

4 × 5 = _____

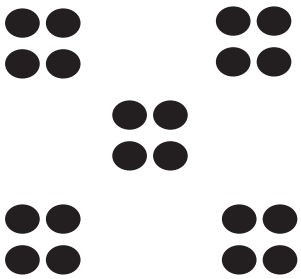

b. 5 groups of four = _____

5 fours = _____

5 × 4 = _____

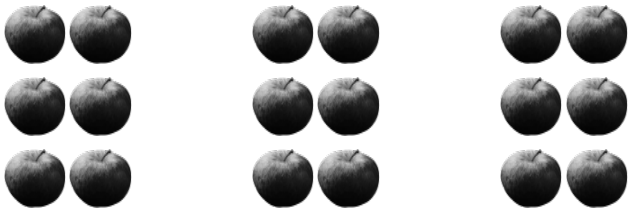

c. 6 + 6 + 6 = _____

_____ groups of six = _____

3 × _____ = _____

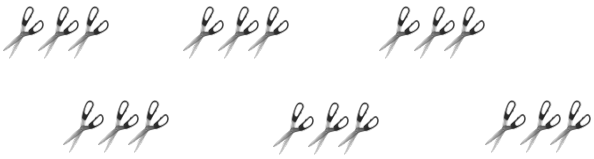

d. 3 + ____ + ____ + ____ + ____ + ____ = _____

6 groups of _____ = _____

6 × _____ = _____

©2015 Great Minds. eureka-math.org

2.

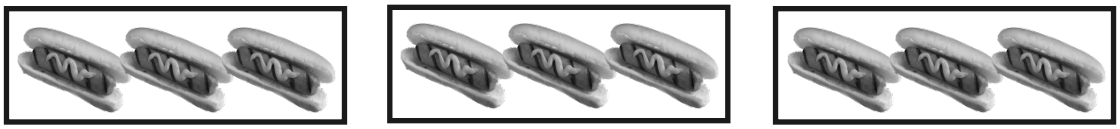

The picture below shows 3 groups of hot dogs. Does the picture show 3 × 3? Explain why or why not.

3. Draw a picture to show 4 × 2 = 8.

4.

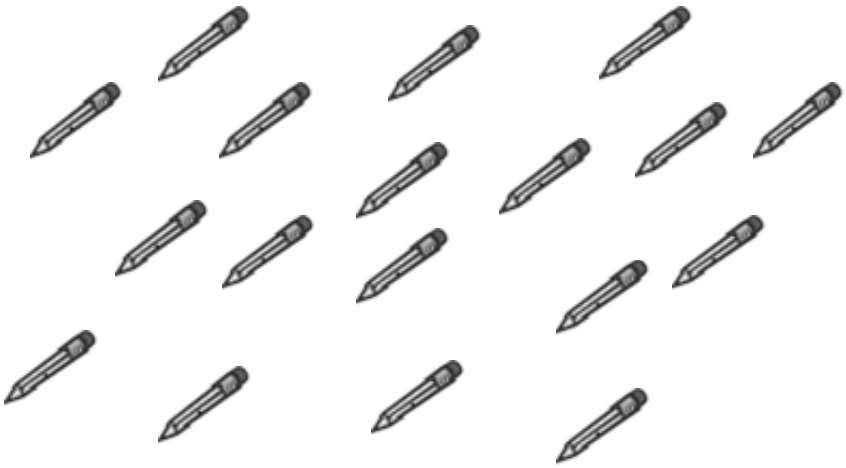

Circle the pencils below to show 3 groups of 6. Write a repeated addition and a multiplication sentence to represent the picture.

©2015 Great Minds. eureka-math.org

Name _____ Date _____

Use the arrays below to answer each set of questions.

1. 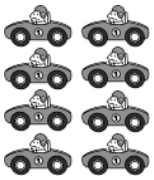

a. How many rows of cars are there? _____

b. How many cars are there in each row? _____

2. 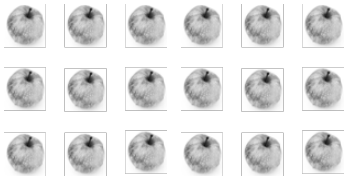

a. What is the number of rows? _____

b. What is the number of objects in each row? _____

3. 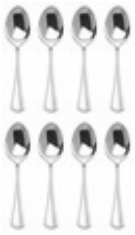

a. There are 4 spoons in each row. How many spoons are in 2 rows? _____

b. Write a multiplication expression to describe the array. _____

4. 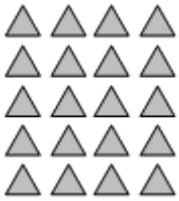

a. There are 5 rows of triangles. How many triangles are in each row? _____

b. Write a multiplication expression to describe the total number of triangles.

_____

©2015 Great Minds. eureka-math.org

5.

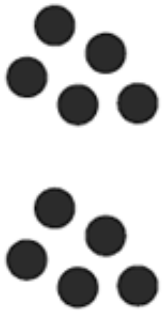

The dots below show 2 groups of 5.

a. Redraw the dots as an array that shows 2 rows of 5.

b. Compare the drawing to your array. Write at least 1 reason why they are the same and 1 reason why they are different.

6. Emma collects rocks. She arranges them in 4 rows of 3. Draw Emma's array to show how many rocks she has altogether. Then, write a multiplication equation to describe the array.

7. Joshua organizes cans of food into an array. He thinks, "My cans show 5 × 3!" Draw Joshua's array to find the total number of cans he organizes.

©2015 Great Minds. eureka-math.org

Name _____ Date _____

Use the arrays below to answer each set of questions.

1. 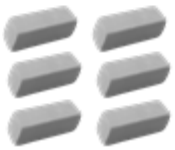

a. How many rows of erasers are there? _____

b. How many erasers are there in each row? _____

2. 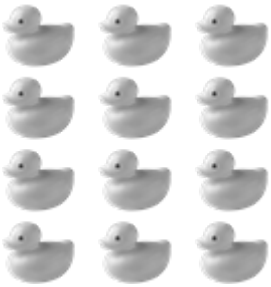

a. What is the number of rows? _____

b. What is the number of objects in each row? _____

3. 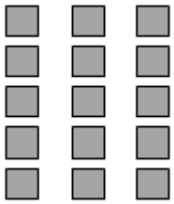

a. There are 3 squares in each row. How many squares are in 5 rows? _____

b. Write a multiplication expression to describe the array. _____

4. 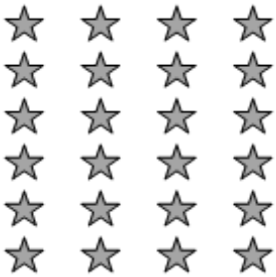

a. There are 6 rows of stars. How many stars are in each row? _____

b. Write a multiplication expression to describe the array. _____

©2015 Great Minds. eureka-math.org

5.

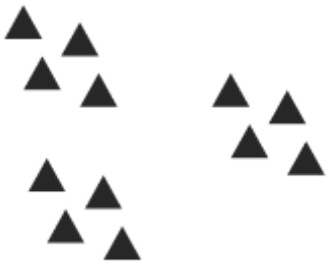

The triangles below show 3 groups of four.

a. Redraw the triangles as an array that shows 3 rows of four.

b. Compare the drawing to your array. How are they the same? How are they different?

6. Roger has a collection of stamps. He arranges the stamps into 5 rows of four. Draw an array to represent Roger's stamps. Then, write a multiplication equation to describe the array.

7. Kimberly arranges her 18 markers as an array. Draw an array that Kimberly might make. Then, write a multiplication equation to describe your array.

©2015 Great Minds. eureka-math.org

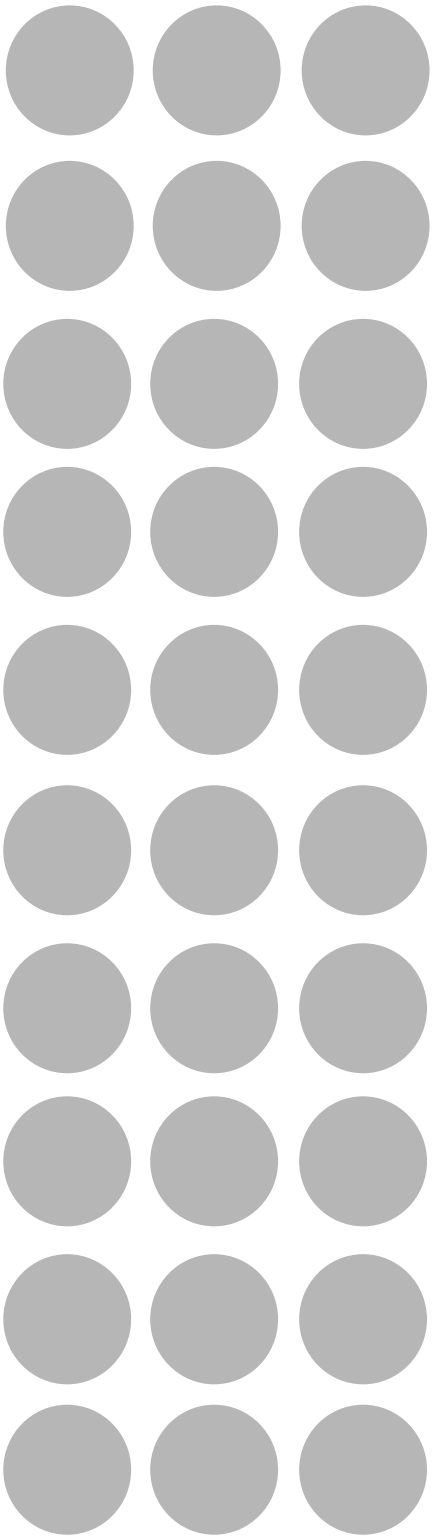

threes array

©2015 Great Minds. eureka-math.org

Name _____ Date _____

Solve Problems 1–4 using the pictures provided for each problem.

1.

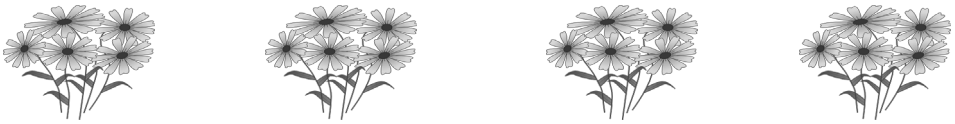

There are 5 flowers in each bunch. How many flowers are in 4 bunches?

a. Number of groups: _____ Size of each group: _____

b. 4 × 5 = _____

c. There are _____ flowers altogether.

2.

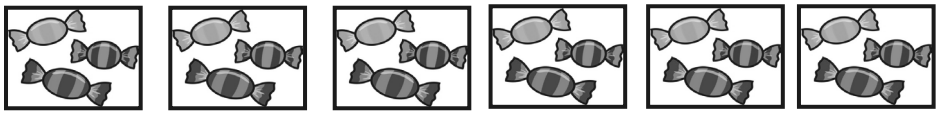

There are _____ candies in each box. How many candies are in 6 boxes?

a. Number of groups: _____ Size of each group: _____

b. 6 × _____ = _____

c. There are _____ candies altogether.

3.

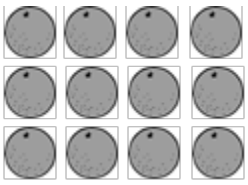

There are 4 oranges in each row. How many oranges are there in _____ rows?

a. Number of rows: _____ Size of each row: _____

b. _____ × 4 = _____

c. There are _____ oranges altogether.

©2015 Great Minds. eureka-math.org

4.

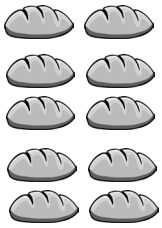

There are _____ loaves of bread in each row. How many loaves of bread are there in 5 rows?

a. Number of rows: _____ Size of each row: _____

b. _____ × _____ = _____

c. There are _____ loaves of bread altogether.

5. a. Write a multiplication equation for the array shown below.

X X X
X X X
X X X
X X X

b. Draw a number bond for the array where each part represents the amount in one row.

6. Draw an array using factors 2 and 3. Then, show a number bond where each part represents the amount in one row.

©2015 Great Minds. eureka-math.org

Name _____ Date _____

Solve Problems 1–4 using the pictures provided for each problem.

1.

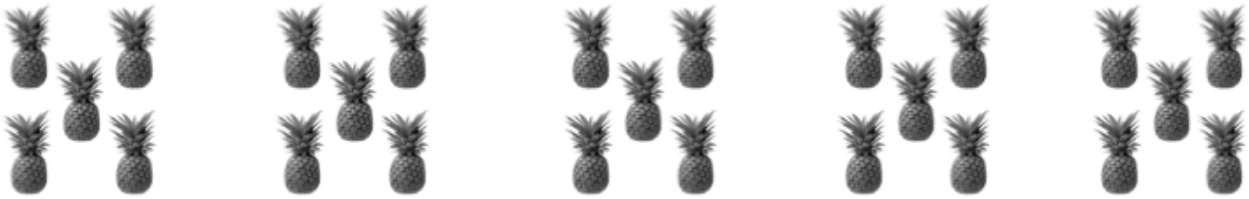

There are 5 pineapples in each group. How many pineapples are there in 5 groups?

a. Number of groups: _____ Size of each group: _____

b. 5 × 5 = _____

c. There are _____ pineapples altogether.

2.

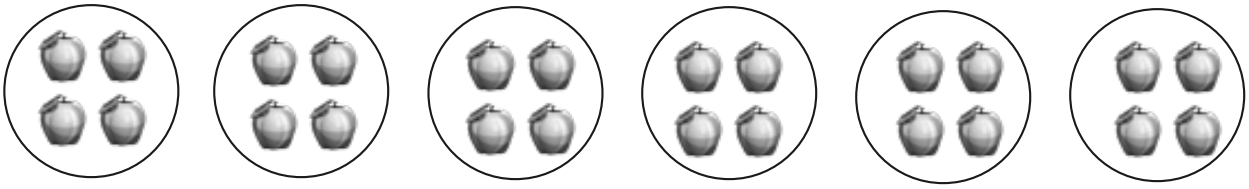

There are _____ apples in each basket. How many apples are there in 6 baskets?

a. Number of groups: _____ Size of each group: _____

b. 6 × _____ = _____

c. There are _____ apples altogether.

©2015 Great Minds. eureka-math.org

3.

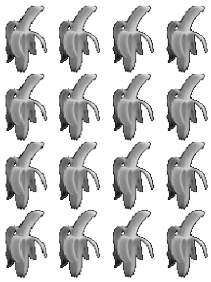

There are 4 bananas in each row. How many bananas are there in _____ rows?

a. Number of rows: _____ Size of each row: _____

b. _____ × 4 = _____

c. There are _____ bananas altogether.

4.

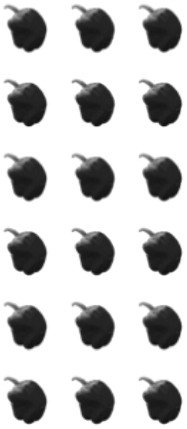

There are _____ peppers in each row. How many peppers are there in 6 rows?

a. Number of rows: _____ Size of each row: _____

b. _____ × _____ = _____

c. There are _____ peppers altogether.

---

5. Draw an array using factors 4 and 2. Then, show a number bond where each part represents the amount in one row.

©2015 Great Minds. eureka-math.org

Name _____ Date _____

1.

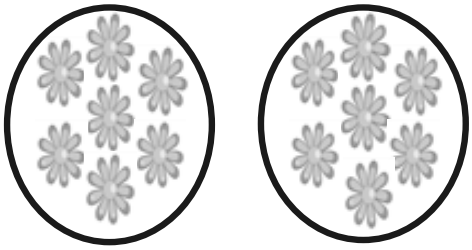

14 flowers are divided into 2 equal groups.

There are _____ flowers in each group.

2.

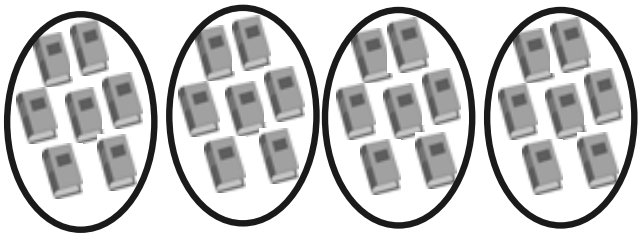

28 books are divided into 4 equal groups.

There are _____ books in each group.

3.

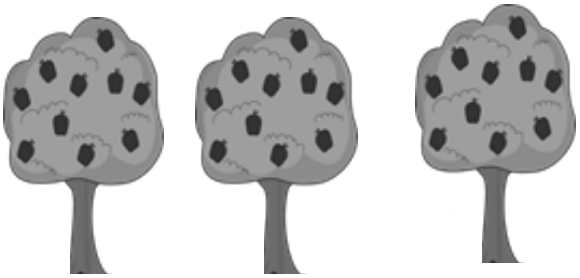

30 apples are divided into _____ equal groups.

There are _____ apples in each group.

4.

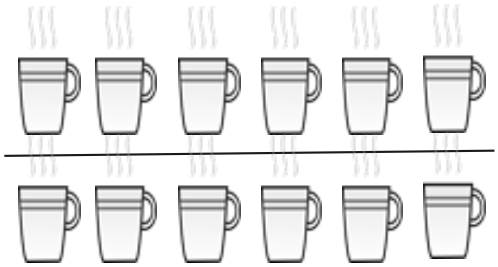

_____ cups are divided into _____ equal groups.

There are _____ cups in each group.

12 ÷ 2 = _____

5.

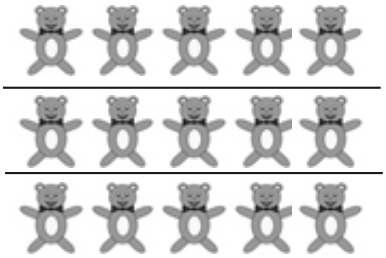

There are _____ toys in each group.

15 ÷ 3 = _____

6.

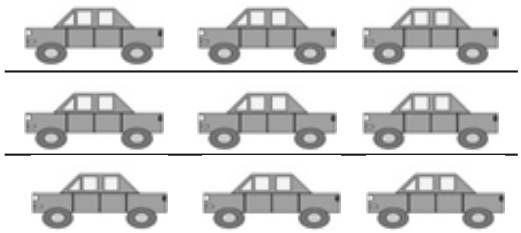

9 ÷ 3 = _____

©2015 Great Minds. eureka-math.org

7.

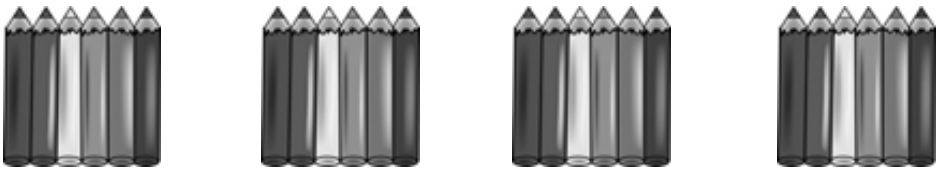

Audrina has 24 colored pencils. She puts them in 4 equal groups. How many colored pencils are in each group?

There are _____ colored pencils in each group.

24 ÷ 4 = _____

8.

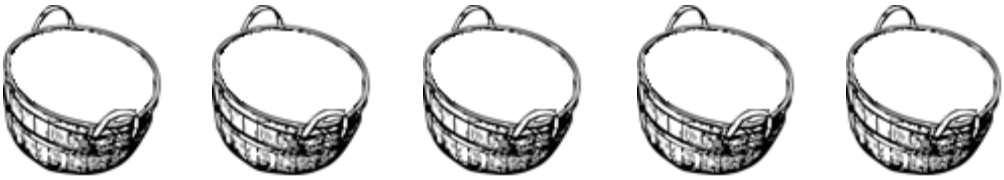

Charlie picks 20 apples. He divides them equally between 5 baskets. Draw the apples in each basket.

There are _____ apples in each basket.

20 ÷ _____ = _____

9.

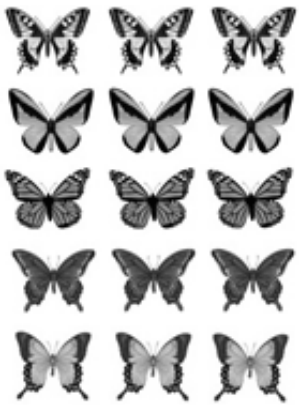

Chelsea collects butterfly stickers. The picture shows how she placed them in her book. Write a division sentence to show how she equally grouped her stickers.

There are _____ butterflies in each row.

_____ ÷ _____ = _____

©2015 Great Minds. eureka-math.org

Name _____ Date _____

1.

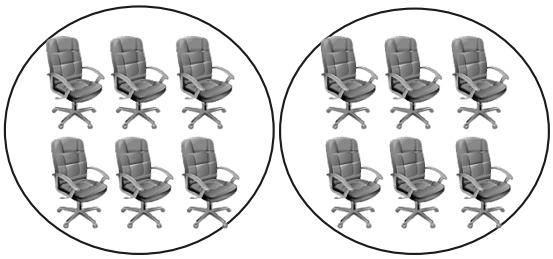

12 chairs are divided into 2 equal groups.

There are _____ chairs in each group.

2.

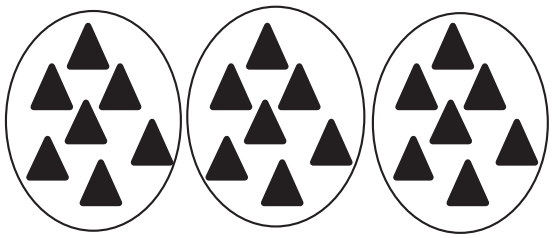

21 triangles are divided into 3 equal groups.

There are _____ triangles in each group.

3.

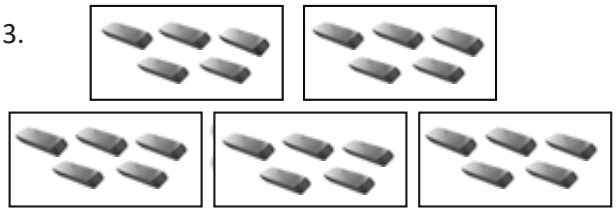

25 erasers are divided into _____ equal groups.

There are _____ erasers in each group.

4.

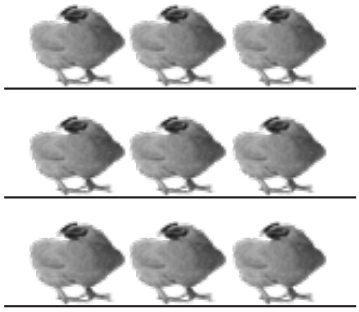

_____ chickens are divided into _____ equal groups.

There are _____ chickens in each group.

9 ÷ 3 = _____

5.

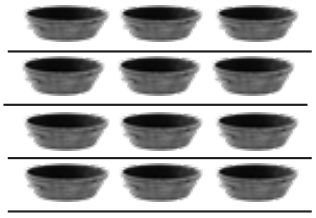

There are _____ buckets in each group.

12 ÷ 4 = _____

6.

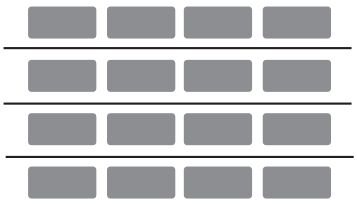

16 ÷ 4 = _____

©2015 Great Minds. eureka-math.org

7.

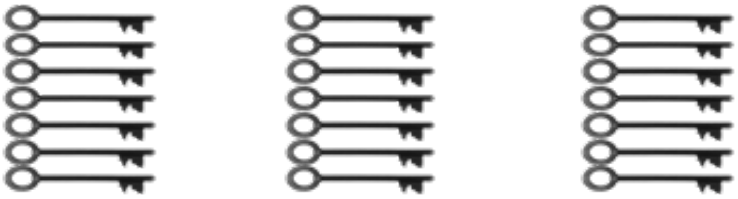

Andrew has 21 keys. He puts them in 3 equal groups. How many keys are in each group?

There are _____ keys in each group.

21 ÷ 3 = _____

8. Mr. Doyle has 20 pencils. He divides them equally between 4 tables. Draw the pencils on each table.

There are _____ pencils on each table.

20 ÷ _____ = _____

9.

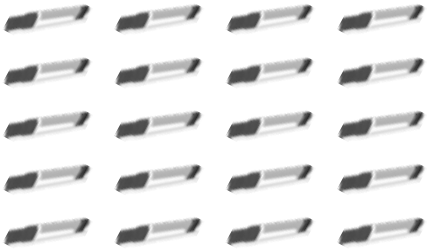

Jenna has markers. The picture shows how she placed them on her desk. Write a division sentence to represent how she equally grouped her markers.

There are _____ markers in each row.

_____ ÷ _____ = _____

©2015 Great Minds. eureka-math.org

Name _____ Date _____

1.

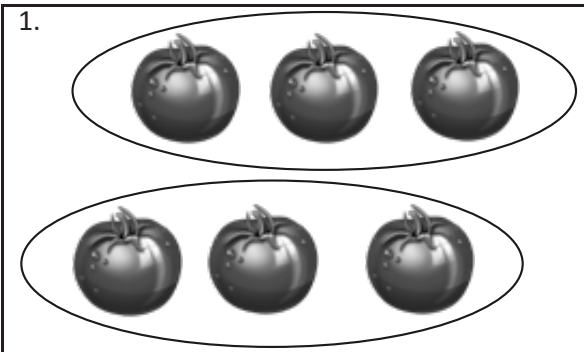

Divide 6 tomatoes into groups of 3.

There are _____ groups of 3 tomatoes.

6 ÷ 3 = 2

2.

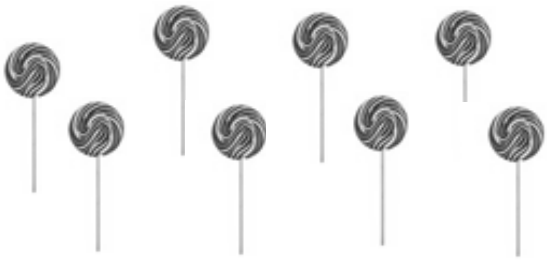

Divide 8 lollipops into groups of 2.

There are _____ groups.

8 ÷ 2 = _____

3.

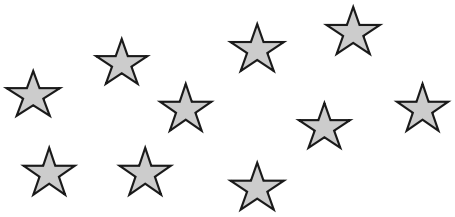

Divide 10 stars into groups of 5.

10 ÷ 5 = _____

4.

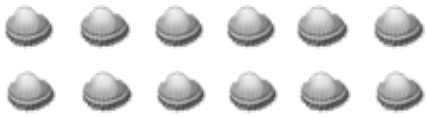

Divide the shells to show 12 ÷ 3 = _____, where the unknown represents the number of groups.

How many groups are there? _____

©2015 Great Minds. eureka-math.org

5.

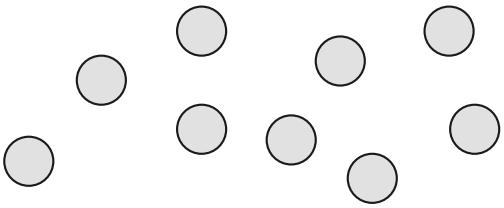

Rachel has 9 crackers. She puts 3 crackers in each bag. Circle the crackers to show Rachel's bags.

a. Write a division sentence where the answer represents the number of Rachel's bags.

b. Draw a number bond to represent the problem.

6. Jameisha has 16 wheels to make toy cars. She uses 4 wheels for each car.

a. Use a count-by to find the number of cars Jameisha can build. Make a drawing to match your counting.

b. Write a division sentence to represent the problem.

©2015 Great Minds. eureka-math.org

Name _____ Date _____

1.

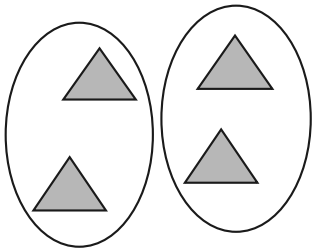

Divide 4 triangles into groups of 2.

There are _____ groups of 2 triangles.

4 ÷ 2 = 2

2.

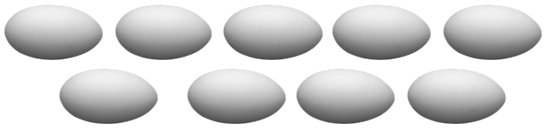

Divide 9 eggs into groups of 3.

There are _____ groups.

9 ÷ 3 = _____

3.

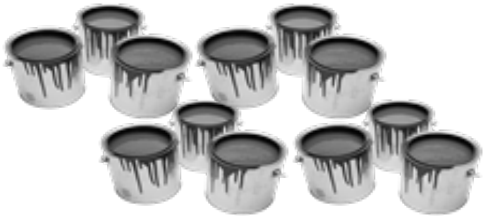

Divide 12 buckets of paint into groups of 3.

12 ÷ 3 = _____

4.

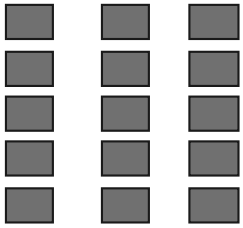

Group the squares to show 15 ÷ 5 = _____, where the unknown represents the number of groups.

How many groups are there? _____

©2015 Great Minds. eureka-math.org

5.

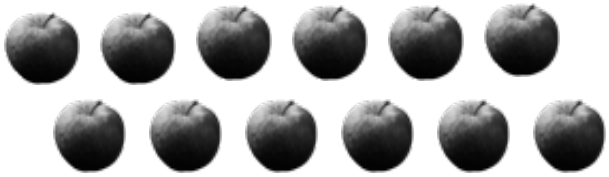

Daniel has 12 apples. He puts 6 apples in each bag. Circle the apples to find the number of bags Daniel makes.

a. Write a division sentence where the answer represents the number of Daniel's bags.

b. Draw a number bond to represent the problem.

6. Jacob draws cats. He draws 4 legs on each cat for a total of 24 legs.

a. Use a count-by to find the number of cats Jacob draws. Make a drawing to match your counting.

b. Write a division sentence to represent the problem.

©2015 Great Minds. eureka-math.org

Name _____ Date _____

1.

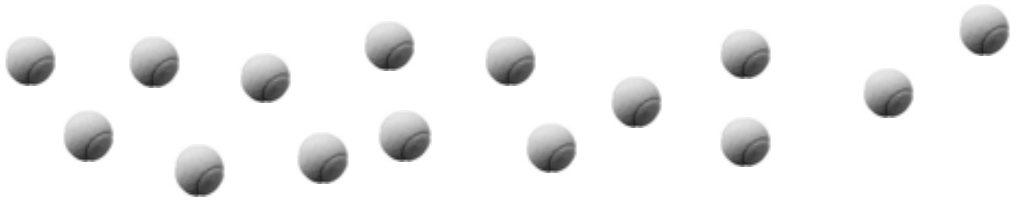

Rick puts 15 tennis balls into cans. Each can holds 3 balls. Circle groups of 3 to show the balls in each can.

Rick needs _____ cans.

_____ × 3 = 15

15 ÷ 3 = _____

---

2. Rick uses 15 tennis balls to make 5 equal groups. Draw to show how many tennis balls are in each group.

There are _____ tennis balls in each group.

5 × _____ = 15

15 ÷ 5 = _____

---

3. Use an array to model Problem 1.

a. _____ × 3 = 15

15 ÷ 3 = _____

The number in the blanks represents

_____.

b. 5 × _____ = 15

15 ÷ 5 = _____

The number in the blanks represents

_____.

©2015 Great Minds. eureka-math.org

4. Deena makes 21 jars of tomato sauce. She puts 7 jars in each box to sell at the market. How many boxes does Deena need?

21 ÷ 7 = _____

_____ × 7 = 21

What is the meaning of the unknown factor and quotient? _____

5. The teacher gives the equation 4 × ____ = 12. Charlie finds the answer by writing and solving 12 ÷ 4 = ____. Explain why Charlie's method works.

6. The blanks in Problem 5 represent the size of the groups. Draw an array to represent the equations.

©2015 Great Minds. eureka-math.org

Name _____ Date _____

1.

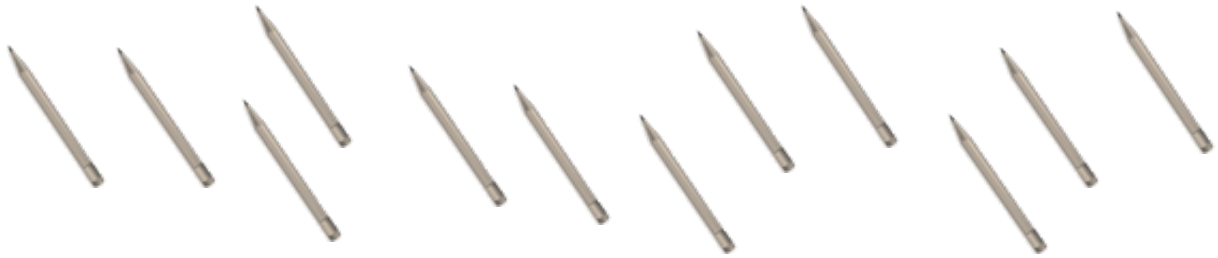

Mr. Hannigan puts 12 pencils into boxes. Each box holds 4 pencils. Circle groups of 4 to show the pencils in each box.

Mr. Hannigan needs _____ boxes.

_____ × 4 = 12

12 ÷ 4 = _____

---

2. Mr. Hannigan places 12 pencils into 3 equal groups. Draw to show how many pencils are in each group.

There are _____ pencils in each group.

3 × _____ = 12

12 ÷ 3 = _____

---

3. Use an array to model Problem 1.

a. _____ × 4 = 12

12 ÷ 4 = _____

The number in the blanks represents

_____.

b. 3 × _____ = 12

12 ÷ 3 = _____

The number in the blanks represents

_____.

©2015 Great Minds. eureka-math.org

4. Judy washes 24 dishes. She then dries and stacks the dishes equally into 4 piles. How many dishes are in each pile?

   24 ÷ 4 = _____

   4 × _____ = 24

   What is the meaning of the unknown factor and quotient? _____

5. Nate solves the equation _____ × 5 = 15 by writing and solving 15 ÷ 5 = ____. Explain why Nate's method works.

6. The blanks in Problem 5 represent the number of groups. Draw an array to represent the equations.

©2015 Great Minds. eureka-math.org

Name _____ Date _____

1. a. Draw an array that shows 6 rows of 2.

   b. Write a multiplication sentence where the first factor represents the number of rows.

   _____ × _____ = _____

2. a. Draw an array that shows 2 rows of 6.

   b. Write a multiplication sentence where the first factor represents the number of rows.

   _____ × _____ = _____

3. a. Turn your paper to look at the arrays in Problems 1 and 2 in different ways. What is the same and what is different about them?

   b. Why are the factors in your multiplication sentences in a different order?

4. Write a multiplication sentence for each expression. You might skip-count to find the totals.

   a. 6 twos: 6 × 2 = 12

   b. 2 sixes: _____

   c. 7 twos: _____

   d. 2 sevens: _____

   e. 9 twos: _____

   f. 2 nines: _____

   Extension:

   g. 11 twos: _____

   h. 2 twelves: _____

©2015 Great Minds. eureka-math.org

5. Write and solve multiplication sentences where the second factor represents the size of the row.

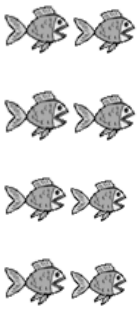

_____

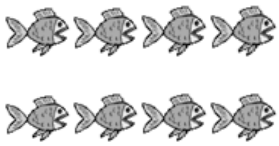

_____

6. Ms. Nenadal writes 2 × 7 = 7 × 2 on the board. Do you agree or disagree? Draw arrays to help explain your thinking.

7. Find the missing factor to make each equation true.

5 × 2 = 2 × _____

_____ × 8 = 8 × 2

2 × 10 = _____ × 2

2 × _____ = 9 × 2

8. Jada gets 2 new packs of erasers. Each pack has 6 erasers in it.
   a. Draw an array to show how many erasers Jada has altogether.

   b. Write and solve a multiplication sentence to describe the array.

   c. Use the commutative property to write and solve a different multiplication sentence for the array.

©2015 Great Minds. eureka-math.org

Name _____ Date _____

1. a. Draw an array that shows 7 rows of 2.

b. Write a multiplication sentence where the first factor represents the number of rows.

_____ × _____ = _____

2. a. Draw an array that shows 2 rows of 7.

b. Write a multiplication sentence where the first factor represents the number of rows.

_____ × _____ = _____

3. a. Turn your paper to look at the arrays in Problems 1 and 2 in different ways. What is the same and what is different about them?

b. Why are the factors in your multiplication sentences in a different order?

4. Write a multiplication sentence to match the number of groups. Skip-count to find the totals. The first one is done for you.

a. 2 twos: 2 × 2 = 4

b. 3 twos: _____

c. 2 threes: _____

d. 2 fours: _____

e. 4 twos: _____

f. 5 twos: _____

g. 2 fives: _____

h. 6 twos: _____

i. 2 sixes: _____

©2015 Great Minds. eureka-math.org

5. Write and solve multiplication sentences where the second factor represents the size of the row.

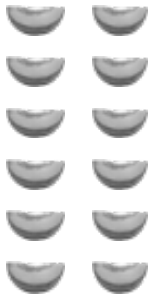

_____

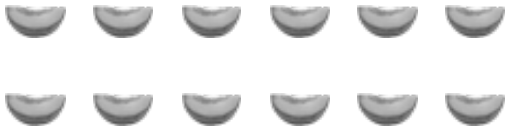

_____

6. Angel writes 2 × 8 = 8 × 2 in his notebook. Do you agree or disagree? Draw arrays to help explain your thinking.

7. Find the missing factor to make each equation true.

2 × 6 = 6 × _____	**_____ × 2 = 2 × 7**	**9 × 2 = _____ × 9**	**2 × ____ = 10 × 2**

8. Tamia buys 2 bags of candy. Each bag has 7 pieces of candy in it.
   a. Draw an array to show how many pieces of candy Tamia has altogether.

   b. Write and solve a multiplication sentence to describe the array.

   c. Use the commutative property to write and solve a different multiplication sentence for the array.

©2015 Great Minds. eureka-math.org

Name _____ Date _____

1. Draw an array that shows 5 rows of 3.

2. Draw an array that shows 3 rows of 5.

3. Write multiplication expressions for the arrays in Problems 1 and 2. Let the first factor in each expression represent the number of rows. Use the commutative property to make sure the equation below is true.

_____ × _____ = _____ × _____

Problem 1 **Problem 2**

4. Write a multiplication sentence for each expression. You might skip-count to find the totals. The first one is done for you.

a. 2 threes: 2 × 3 = 6

b. 3 twos: _____

c. 3 fours: _____

d. 4 threes: _____

e. 3 sevens: _____

f. 7 threes: _____

g. 3 nines: _____

h. 9 threes: _____

i. 10 threes: _____

5. Find the unknowns that make the equations true. Then, draw a line to match related facts.

a. 3 + 3 + 3 + 3 + 3 = _____

b. 3 × 9 = _____

c. 7 threes + 1 three = _____

d. 3 × 8 = _____

e. _____ = 5 × 3

f. 27 = 9 × _____

©2015 Great Minds. eureka-math.org

6. Isaac picks 3 tangerines from his tree every day for 7 days.

   a. Use circles to draw an array that represents the tangerines Isaac picks.

   b. How many tangerines does Isaac pick in 7 days? Write and solve a multiplication sentence to find the total.

   c. Isaac decides to pick 3 tangerines every day for 3 more days. Draw x's to show the new tangerines on the array in Part (a).

   d. Write and solve a multiplication sentence to find the total number of tangerines Isaac picks.

7. Sarah buys bottles of soap. Each bottle costs $2.

   a. How much money does Sarah spend if she buys 3 bottles of soap?

   _____ × _____ = $_____

   b. How much money does Sarah spend if she buys 6 bottles of soap?

   _____ × _____ = $_____

©2015 Great Minds. eureka-math.org

Name _____ Date _____

1. Draw an array that shows 6 rows of 3.

2. Draw an array that shows 3 rows of 6.

3. Write multiplication expressions for the arrays in Problems 1 and 2. Let the first factor in each expression represent the number of rows. Use the commutative property to make sure the equation below is true.

_____ × _____ = _____ × _____

Problem 1 **Problem 2**

4. Write a multiplication sentence for each expression. You might skip-count to find the totals. The first one is done for you.

a. 5 threes: 5 × 3 = 15

b. 3 fives: _____

c. 6 threes: _____

d. 3 sixes: _____

e. 7 threes: _____

f. 3 sevens: _____

g. 8 threes: _____

h. 3 nines: _____

i. 10 threes: _____

5. Find the unknowns that make the equations true. Then, draw a line to match related facts.

a. 3 + 3 + 3 + 3 + 3 + 3 = _____

b. 3 × 5 = _____

c. 8 threes + 1 three = _____

d. 3 × 9 = _____

e. _____ = 6 × 3

f. 15 = 5 × _____

©2015 Great Minds. eureka-math.org

6. Fernando puts 3 pictures on each page of his photo album. He puts pictures on 8 pages.

   a. Use circles to draw an array that represents the total number of pictures in Fernando's photo album.

   b. Use your array to write and solve a multiplication sentence to find Fernando's total number of pictures.

   c. Fernando adds 2 more pages to his book. He puts 3 pictures on each new page. Draw x's to show the new pictures on the array in Part (a).

   d. Write and solve a multiplication sentence to find the new total number of pictures in Fernando's album.

7. Ivania recycles. She gets 3 cents for every can she recycles.

   a. How much money does Ivania make if she recycles 4 cans?

   _____ × _____ = _____ cents

   b. How much money does Ivania make if she recycles 7 cans?

   _____ × _____ = _____ cents

©2015 Great Minds. eureka-math.org

Name _____ Date _____

1.

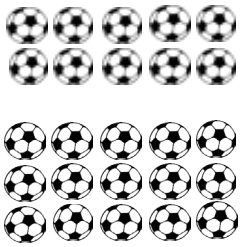

The team organizes soccer balls into 2 rows of 5. The coach adds 3 rows of 5 soccer balls. Complete the equations to describe the total array.

a. (5 + 5) + (5 + 5 + 5) = _____

b. 2 fives + _____ fives = _____ fives

c. _____ × 5 = _____

2.

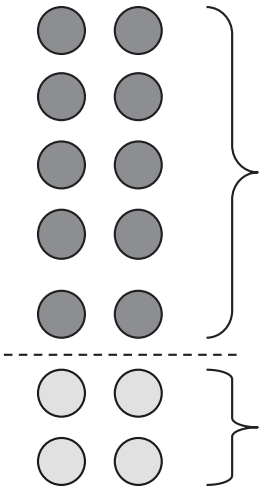

7 × 2 = _____

5 × 2 = ___

2 × 2 = ___

10 + 4 = _____

_____ × 2 = 14

3.

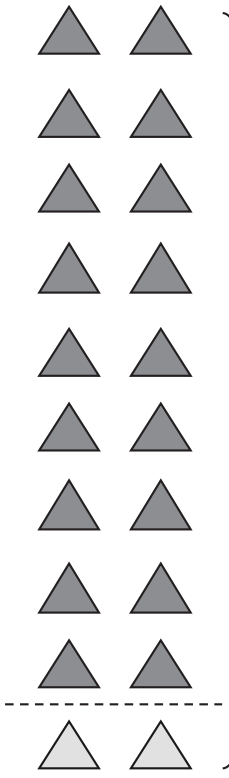

9 × 2 = _____

10 × 2 = ___

1 × 2 = ___

20 – _____ = 18

9 × 2 = _____

©2015 Great Minds. eureka-math.org

4. Matthew organizes his baseball cards in 4 rows of 3.

   a. Draw an array that represents Matthew's cards using an x to show each card.

   b. Solve the equation to find Matthew's total number of cards. 4 × 3 = _____

5. Matthew adds 2 more rows. Use circles to show his new cards on the array in Problem 4(a).

   a. Write and solve a multiplication equation to represent the circles you added to the array.

   _____ × 3 = _____

   b. Add the totals from the equations in Problems 4(b) and 5(a) to find Matthew's total cards.

   _____ + _____ = 18

   c. Write the multiplication equation that shows Matthew's total number of cards.

   _____ × _____ = 18

©2015 Great Minds. eureka-math.org

Name _____ Date _____

1.

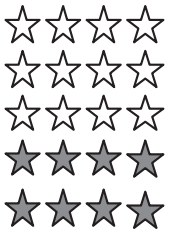

Dan organizes his stickers into 3 rows of four. Irene adds 2 more rows of stickers. Complete the equations to describe the total number of stickers in the array.

a. (4 + 4 + 4) + (4 + 4) = _____

b. 3 fours + _____ fours = _____ fours

c. _____ × 4 = _____

2.

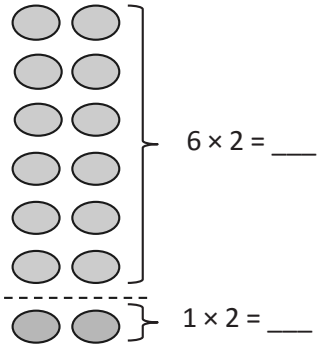

7 × 2 = _____

12 + 2 = _____

_____ × 2 = 14

3.

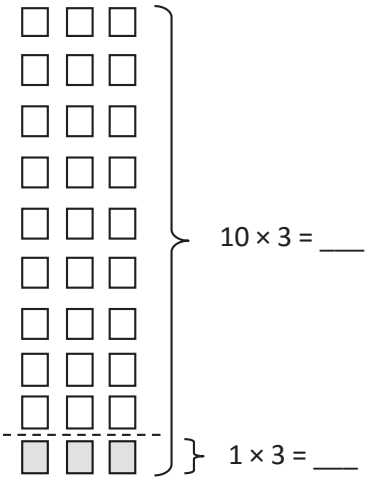

9 × 3 = _____

30 – _____ = 27

_____ × 3 = 27

©2015 Great Minds. eureka-math.org

4. Franklin collects stickers. He organizes his stickers in 5 rows of four.
   a. Draw an array to represent Franklin's stickers. Use an x to show each sticker.

   b. Solve the equation to find Franklin's total number of stickers. 5 × 4 = _____

5. Franklin adds 2 more rows. Use circles to show his new stickers on the array in Problem 4(a).

   a. Write and solve an equation to represent the circles you added to the array.

   _____ × 4 = _____

   b. Complete the equation to show how you add the totals of 2 multiplication facts to find Franklin's total number of stickers.

   _____ + _____ = 28

   c. Complete the unknown to show Franklin's total number of stickers.

   _____ × 4 = 28

©2015 Great Minds. eureka-math.org

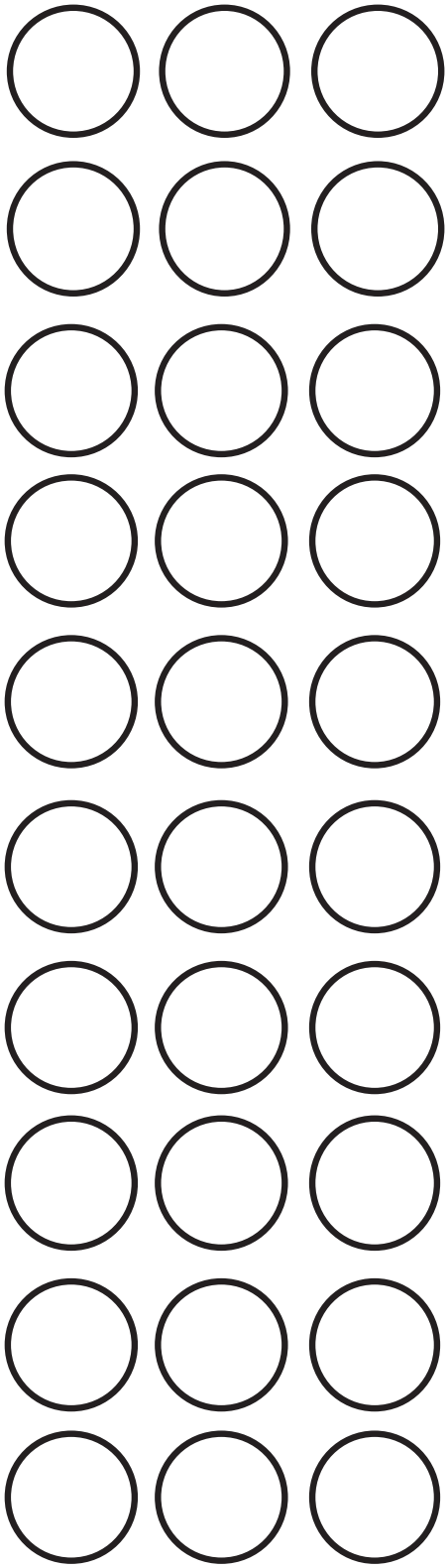

threes array no fill

©2015 Great Minds. eureka-math.org

Name _____ Date _____

1. 7 × 3 = (5 × 3) + (2 × 3) = _____

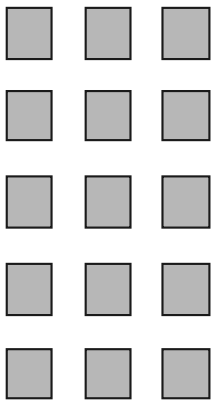

(5 × 3) = 15

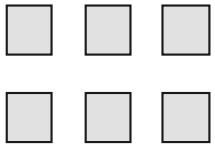

(2 × 3) = _____

(5 × 3) + (2 × 3) = 15 + _____

15 + _____ = _____

2. 8 × 3 = (4 × 3) + (4 × 3) = _____

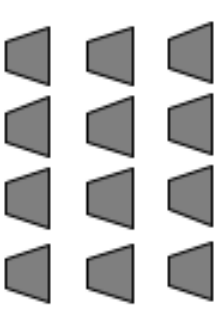

(_____ × 3) = _____

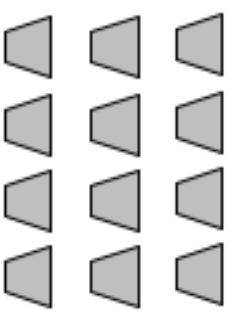

(_____ × 3) = _____

(4 × 3) + (4 × 3) = _____ + _____

_____ × 3 = _____

©2015 Great Minds. eureka-math.org

3. Ruby makes a photo album. One page is shown below. Ruby puts 3 photos in each row.

   a.

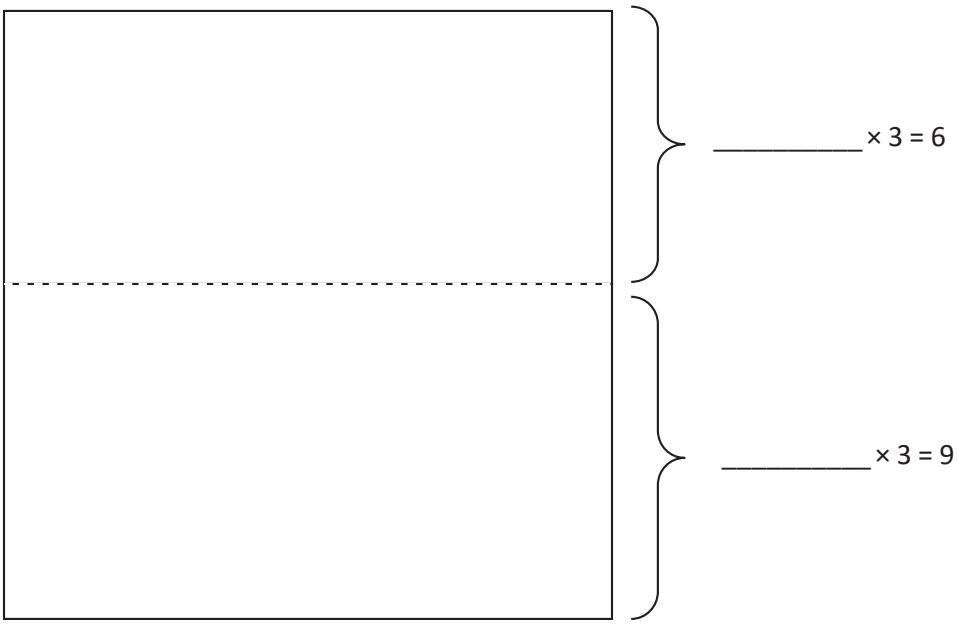

Fill in the equations on the right. Use them to help you draw arrays that show the photos on the top and bottom parts of the page.

   b. Ruby calculates the total number of photos as shown below. Use the array you drew to help explain Ruby's calculation.

5 × 3 = 6 + 9 = 15

©2015 Great Minds. eureka-math.org

Name _____ Date _____

1.

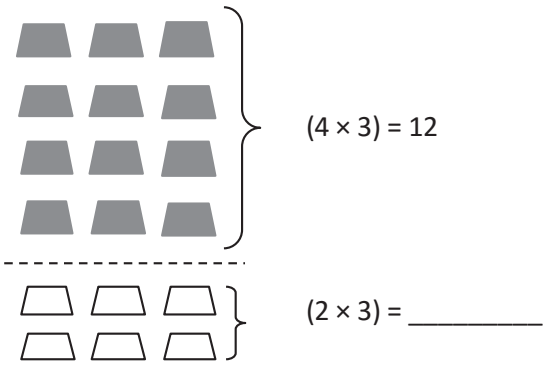

6 × 3 = _____

12 + _____ = _____

6 × 3 = _____

2.

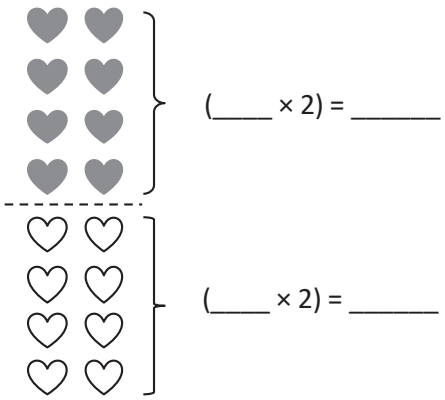

8 × 2 = _____

(4 × 2) + (4 × 2) = _____ + _____

____ × 2 = _____

©2015 Great Minds. eureka-math.org

3. Adriana organizes her books on shelves. She puts 3 books in each row.

   a.

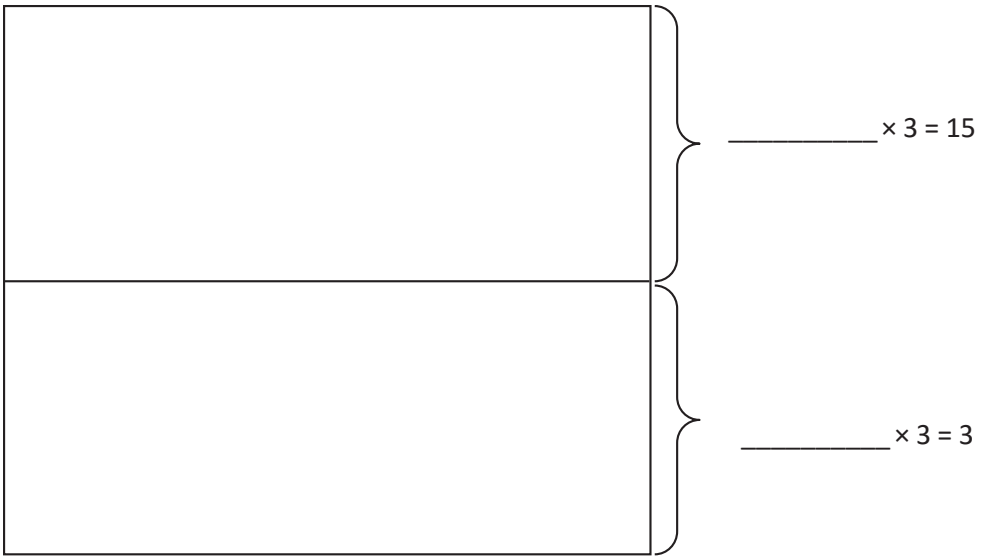

Fill in the equations on the right. Use them to draw arrays that show the books on Adriana's top and bottom shelves.

   b. Adriana calculates the total number of books as shown below. Use the array you drew to help explain Adriana's calculation.

6 × 3 = 15 + 3 = 18

©2015 Great Minds. eureka-math.org

Name _____ Date _____

1. Mrs. Prescott has 12 oranges. She puts 2 oranges in each bag. How many bags does she have?

   a. Draw an array where each column shows a bag of oranges.

   _____ ÷ 2 = _____

   b.

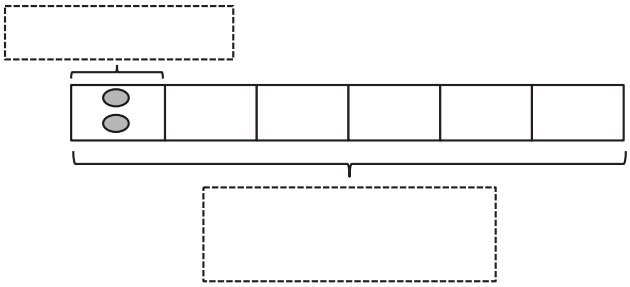

Redraw the oranges in each bag as a unit in the tape diagram. The first unit is done for you. As you draw, label the diagram with known and unknown information from the problem.

2. Mrs. Prescott arranges 18 plums into 6 bags. How many plums are in each bag? Model the problem with both an array and a labeled tape diagram. Show each column as the number of plums in each bag.

There are _____ plums in each bag.

©2015 Great Minds. eureka-math.org

3. Fourteen shopping baskets are stacked equally in 7 piles. How many baskets are in each pile? Model the problem with both an array and a labeled tape diagram. Show each column as the number of baskets in each pile.

4. In the back of the store, Mr. Prescott packs 24 bell peppers equally into 8 bags. How many bell peppers are in each bag? Model the problem with both an array and a labeled tape diagram. Show each column as the number of bell peppers in each bag.

5. Olga saves $2 a week to buy a toy car. The car costs $16. How many weeks will it take her to save enough to buy the toy?

©2015 Great Minds. eureka-math.org

Name _____ Date _____

1. Fred has 10 pears. He puts 2 pears in each basket. How many baskets does he have?

   a. Draw an array where each column represents the number of pears in each basket.

_____ ÷ 2 = _____

   b.

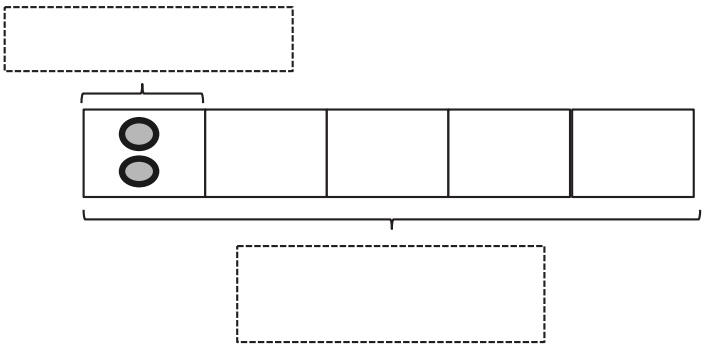

Redraw the pears in each basket as a unit in the tape diagram. Label the diagram with known and unknown information from the problem.

2. Ms. Meyer organizes 15 clipboards equally into 3 boxes. How many clipboards are in each box? Model the problem with both an array and a labeled tape diagram. Show each column as the number of clipboards in each box.

There are _____ clipboards in each box.

©2015 Great Minds. eureka-math.org

3. Sixteen action figures are arranged equally on 2 shelves. How many action figures are on each shelf? Model the problem with both an array and a labeled tape diagram. Show each column as the number of action figures on each shelf.

4. Jasmine puts 18 hats away. She puts an equal number of hats on 3 shelves. How many hats are on each shelf? Model the problem with both an array and a labeled tape diagram. Show each column as the number of hats on each shelf.

5. Corey checks out 2 books a week from the library. How many weeks will it take him to check out a total of 14 books?

©2015 Great Minds. eureka-math.org

Name _____ Date _____

1.

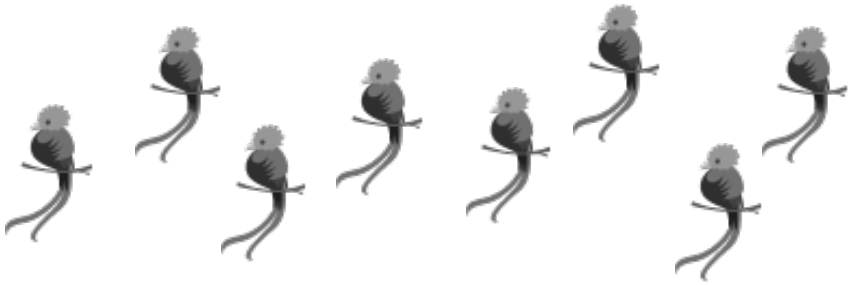

There are 8 birds at the pet store. Two birds are in each cage. Circle to show how many cages there are.

8 ÷ 2 = _____

There are _____ cages of birds.

2.

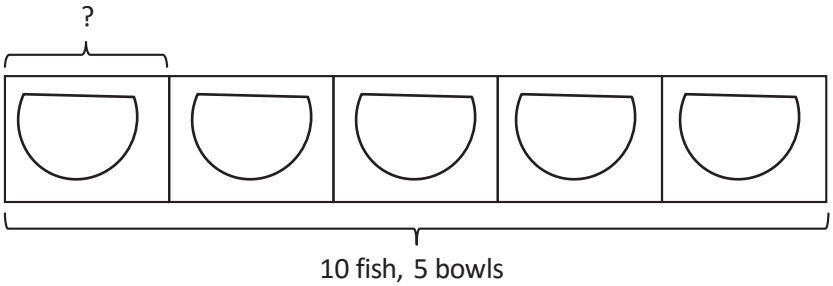

The pet store sells 10 fish. They equally divide the fish into 5 bowls. Draw fish to find the number in each bowl.

5 × _____ = 10

10 ÷ 5 = _____

There are _____ fish in each bowl.

3.

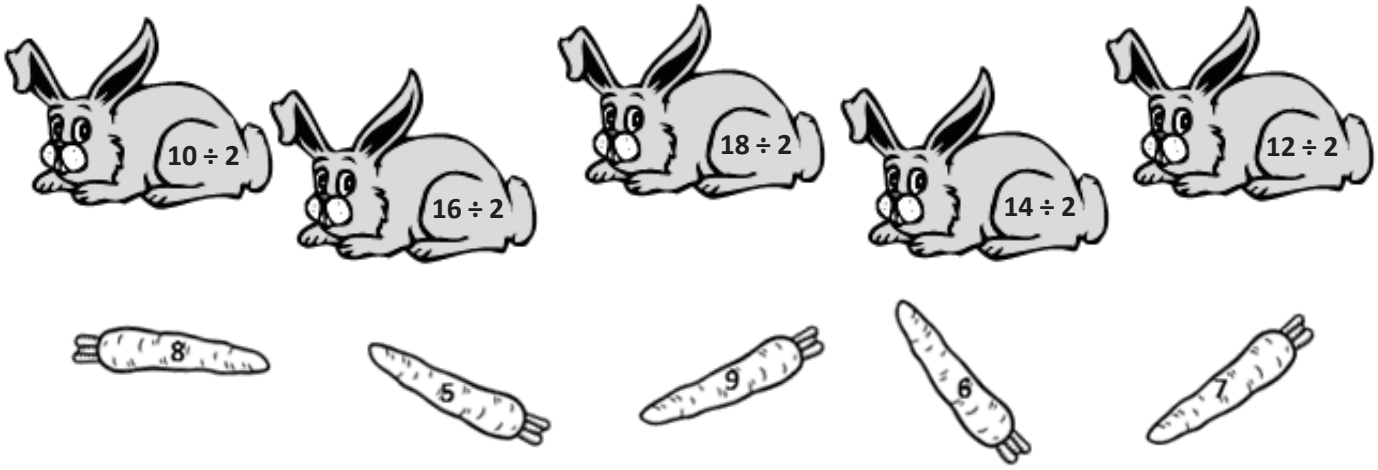

Match.

©2015 Great Minds. eureka-math.org

4.

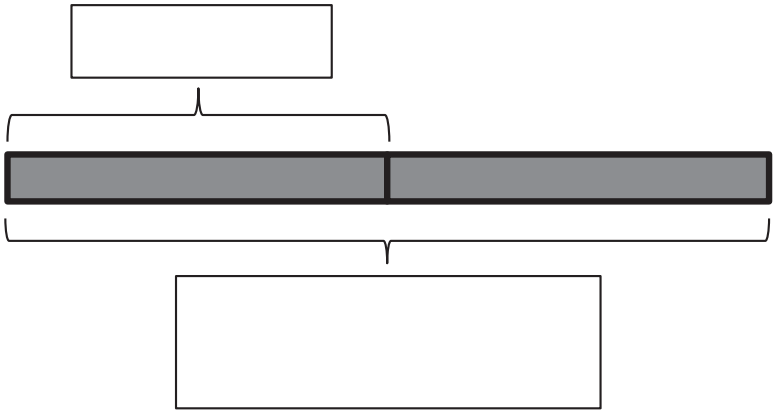

Laina buys 14 meters of ribbon. She cuts her ribbon into 2 equal pieces. How many meters long is each piece? Label the tape diagram to represent the problem, including the unknown.

Each piece is _____ meters long.

---

5. Roy eats 2 cereal bars every morning. Each box has a total of 12 bars. How many days will it take Roy to finish 1 box?

---

6. Sarah and Esther equally share the cost of a present. The present costs $18. How much does Sarah pay?

©2015 Great Minds. eureka-math.org

Name _____ Date _____

1.

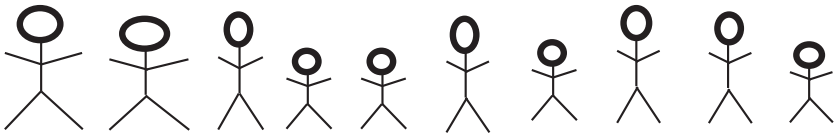

Ten people wait in line for the roller coaster. Two people sit in each car. Circle to find the total number of cars needed.

10 ÷ 2 = _____

There are _____ cars needed.

2.

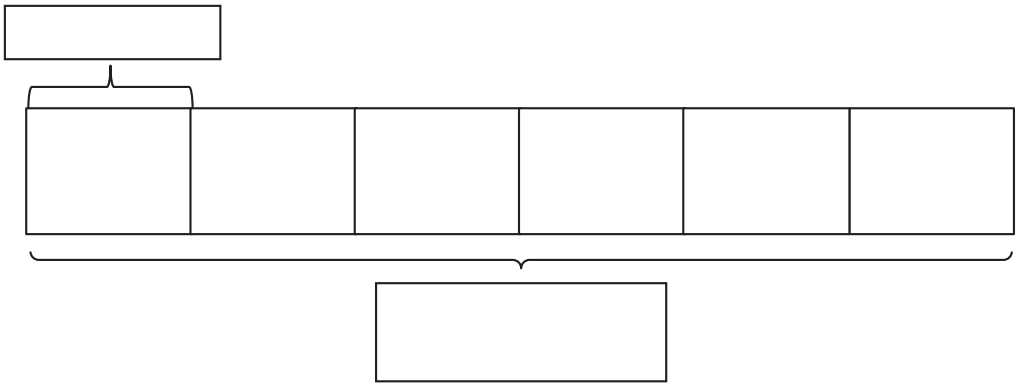

Mr. Ramirez divides 12 frogs equally into 6 groups for students to study. Draw frogs to find the number in each group. Label known and unknown information on the tape diagram to help you solve.

6 × _____ = 12

12 ÷ 6 = _____

There are _____ frogs in each group.

3.

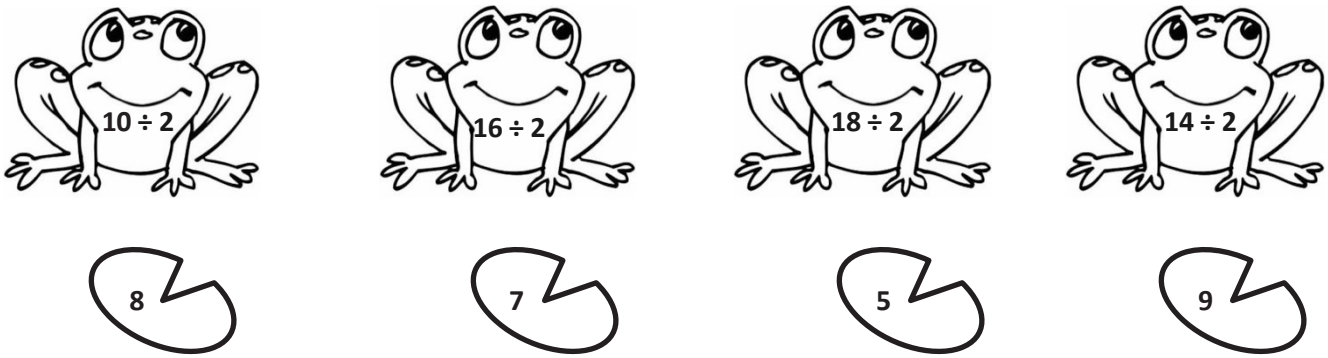

Match.

©2015 Great Minds. eureka-math.org

4.

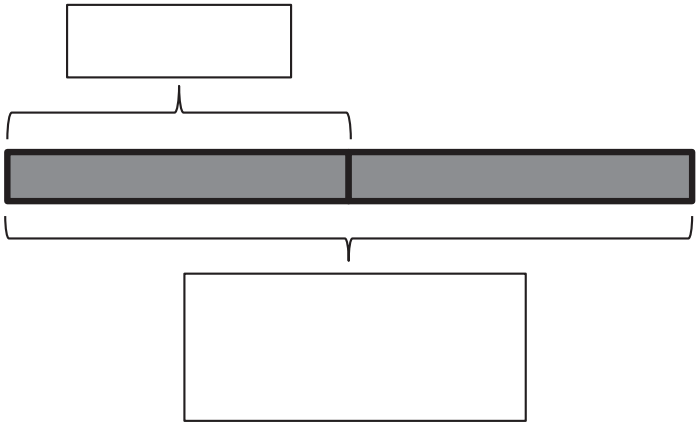

Betsy pours 16 cups of water to equally fill 2 bottles. How many cups of water are in each bottle? Label the tape diagram to represent the problem, including the unknown.

There are _____ cups of water in each bottle.

---

5. An earthworm tunnels 2 centimeters into the ground each day. The earthworm tunnels at about the same pace every day. How many days will it take the earthworm to tunnel 14 centimeters?

---

6. Sebastian and Teshawn go to the movies. The tickets cost $16 in total. The boys share the cost equally. How much does Teshawn pay?

©2015 Great Minds. eureka-math.org

Name _____ Date _____

1.

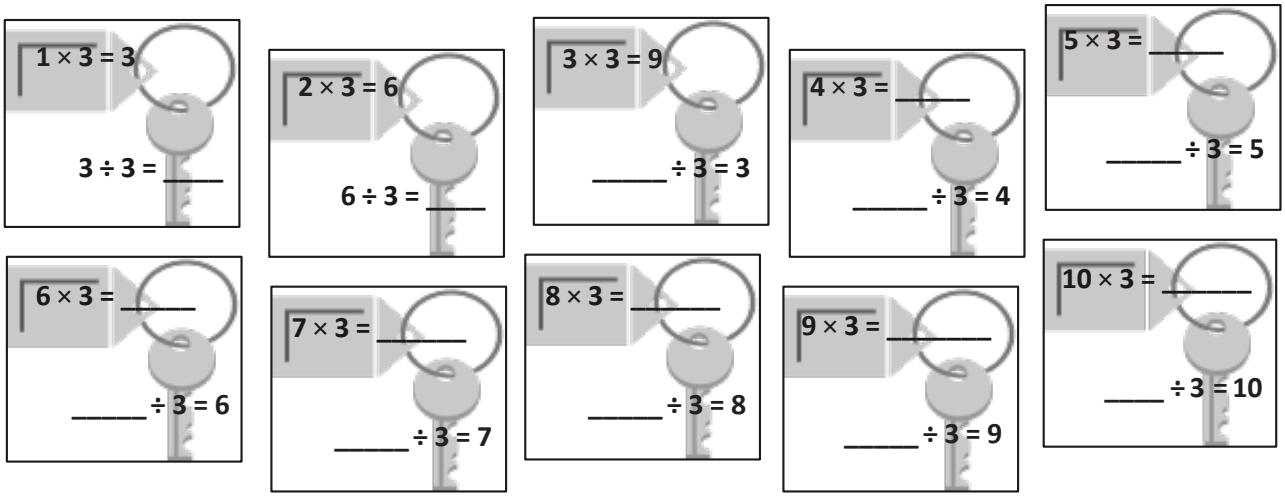

Fill in the blanks to make true number sentences.

2. Mr. Lawton picks tomatoes from his garden. He divides the tomatoes into bags of 3.

   a.

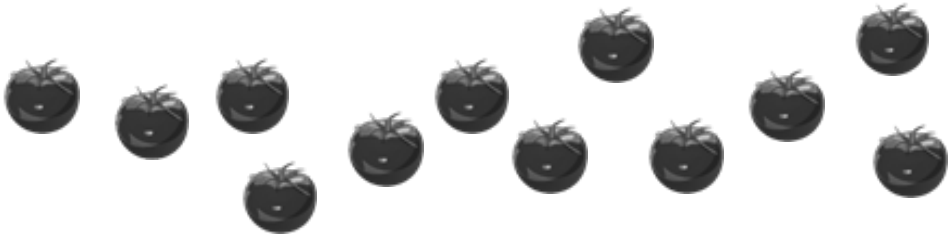

Circle to show how many bags he packs. Then, skip-count to show the total number of tomatoes.

   b. Draw and label a tape diagram to represent the problem.

_____ ÷ 3 = _____

Mr. Lawton packs _____ bags of tomatoes.

©2015 Great Minds. eureka-math.org

3. Camille buys a sheet of stamps that measures 15 centimeters long. Each stamp is 3 centimeters long. How many stamps does Camille buy? Draw and label a tape diagram to solve.

Camille buys _____ stamps.

---

4. Thirty third-graders go on a field trip. They are equally divided into 3 vans. How many students are in each van?

---

5. Some friends spend $24 altogether on frozen yogurt. Each person pays $3. How many people buy frozen yogurt?

©2015 Great Minds. eureka-math.org

Name _____ Date _____

1. Fill in the blanks to make true number sentences.

2 × 3 = 6 6 ÷ 3 = _____	1 × 3 = _____ _____ ÷ 3 = 1	7 × 3 = _____ _____ ÷ 3 = 7	9 × 3 = _____ ____ ÷ 3 = 9

2. Ms. Gillette's pet fish are shown below. She keeps 3 fish in each tank.

   a.

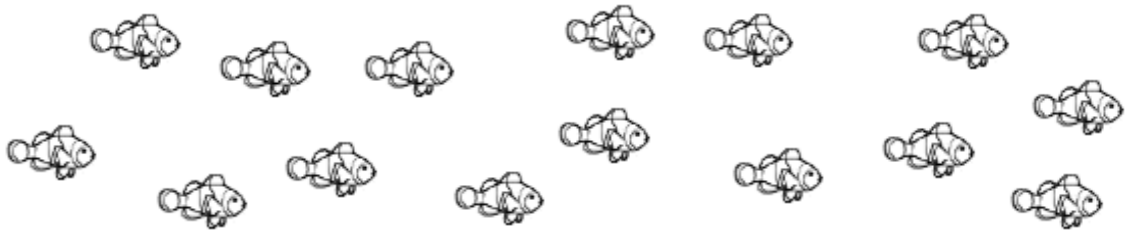

Circle to show how many fish tanks she has. Then, skip-count to find the total number of fish.

   b. Draw and label a tape diagram to represent the problem.

_____ ÷ 3 = _____

Ms. Gillette has _____ fish tanks.

©2015 Great Minds. eureka-math.org

3. Juan buys 18 meters of wire. He cuts the wire into pieces that are each 3 meters long. How many pieces of wire does he cut?

---

4. A teacher has 24 pencils. They are divided equally among 3 students. How many pencils does each student get?

---

5. There are 27 third-graders working in groups of 3. How many groups of third-graders are there?

©2015 Great Minds. eureka-math.org

Name _____ Date _____

1.

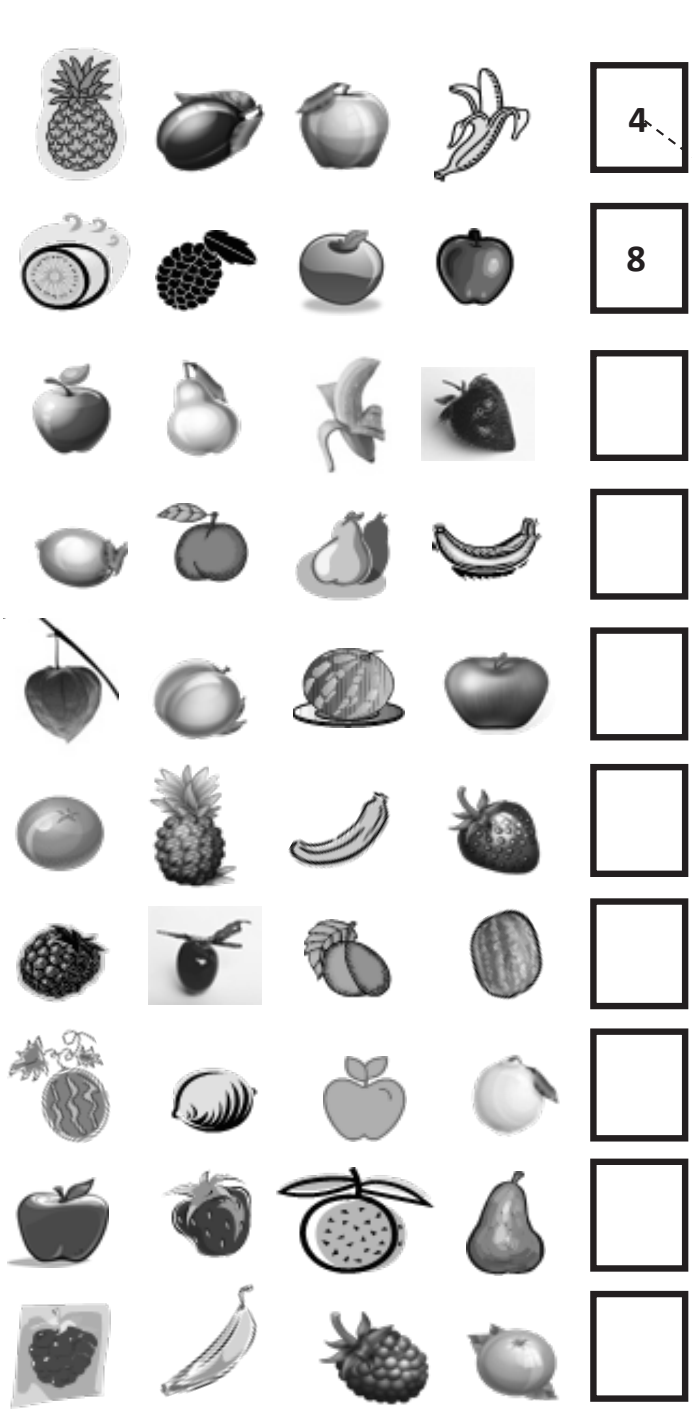

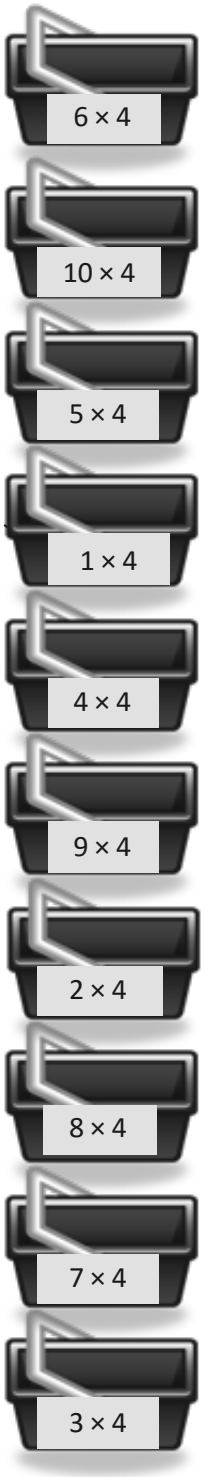

Skip-count by fours. Match each answer to the appropriate expression.

©2015 Great Minds. eureka-math.org

2. Mr. Schmidt replaces each of the 4 wheels on 7 cars. How many wheels does he replace? Draw and label a tape diagram to solve.

Mr. Schmidt replaces _____ wheels.

---

3. Trina makes 4 bracelets. Each bracelet has 6 beads. Draw and label a tape diagram to show the total number of beads Trina uses.

---

4. Find the total number of sides on 5 rectangles.

©2015 Great Minds. eureka-math.org

Name _____ Date _____

1. Skip-count by fours. Match each answer to the appropriate expression.

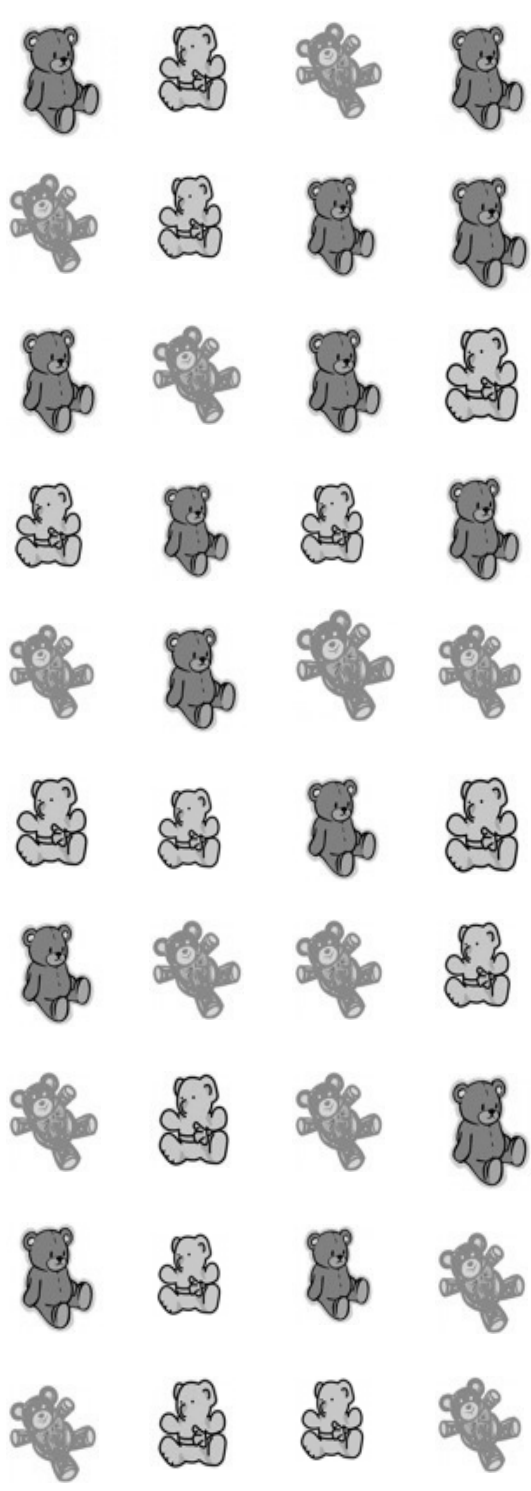

4

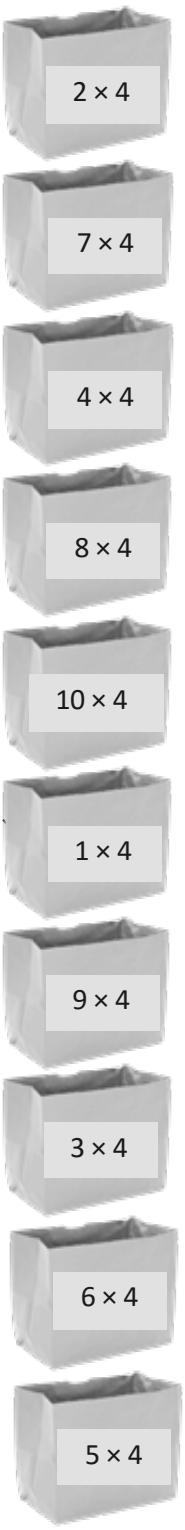

©2015 Great Minds. eureka-math.org

2. Lisa places 5 rows of 4 juice boxes in the refrigerator. Draw an array and skip-count to find the total number of juice boxes.

There are _____ juice boxes in total.

---

3. Six folders are placed on each table. How many folders are there on 4 tables? Draw and label a tape diagram to solve.

---

4. Find the total number of corners on 8 squares.

©2015 Great Minds. eureka-math.org

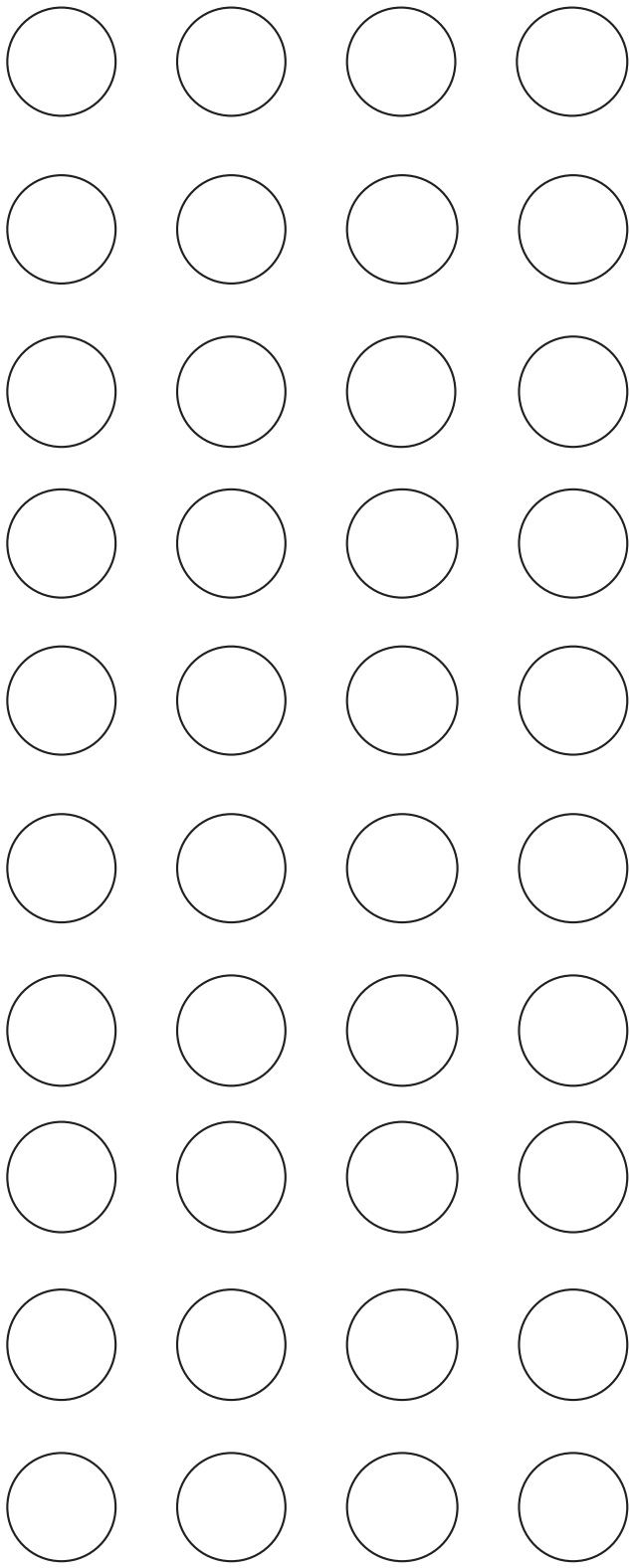

fours array

©2015 Great Minds. eureka-math.org

Name _____ Date _____

1. Label the tape diagrams and complete the equations. Then, draw an array to represent the problems.

a.

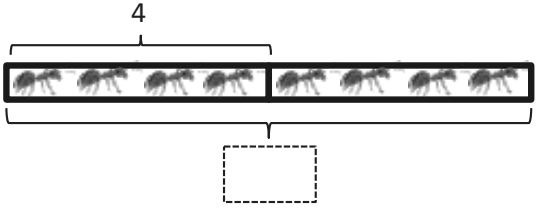

2 × 4 = _____

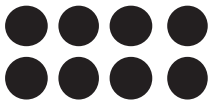

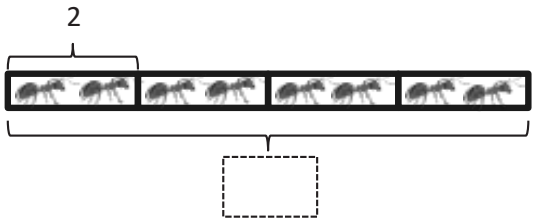

4 × 2 = _____

b.

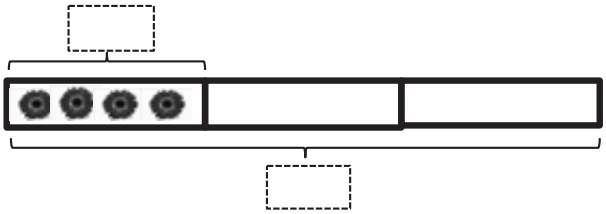

_____ × 4 = _____

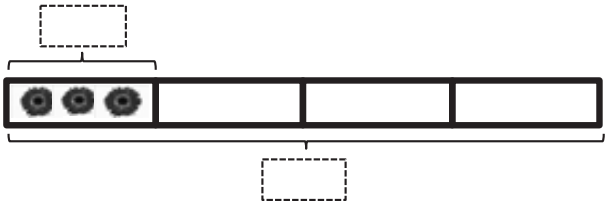

4 × _____ = _____

c.

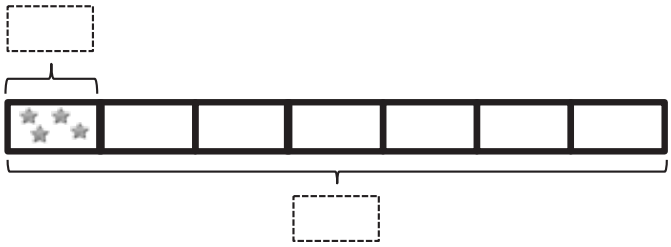

_____ × _____ = 28

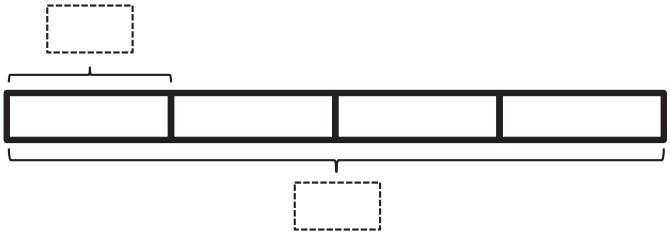

_____ × _____ = 28

©2015 Great Minds. eureka-math.org

2. Draw and label 2 tape diagrams to model why the statement in the box is true.

$4 \times 6 = 6 \times 4$

3. Grace picks 4 flowers from her garden. Each flower has 8 petals. Draw and label a tape diagram to show how many petals there are in total.

4. Michael counts 8 chairs in his dining room. Each chair has 4 legs. How many chair legs are there altogether?

©2015 Great Minds. eureka-math.org

Name _____ Date _____

1. Label the tape diagrams and complete the equations. Then, draw an array to represent the problems.

a.

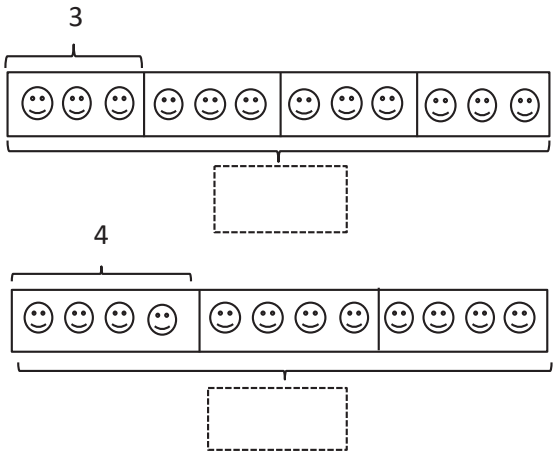

4 × 3 = _____

3 × 4 = _____

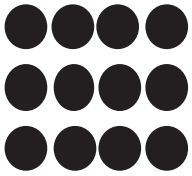

b.

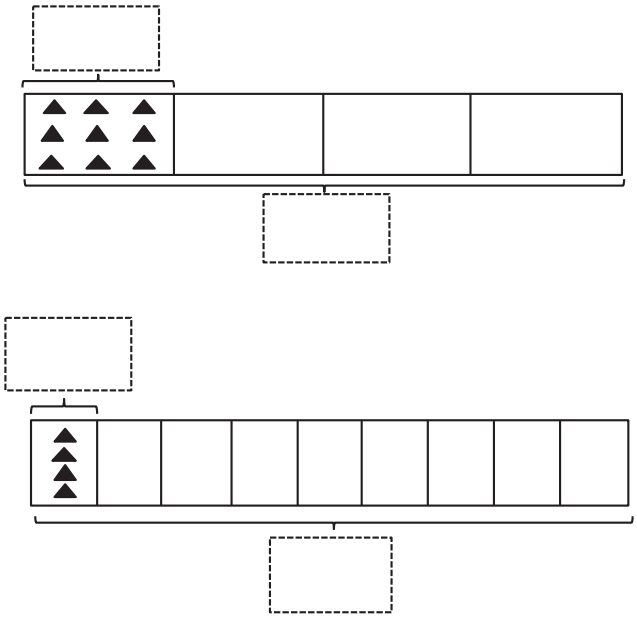

4 × _____ = _____

_____ × 4 = _____

©2015 Great Minds. eureka-math.org

c.

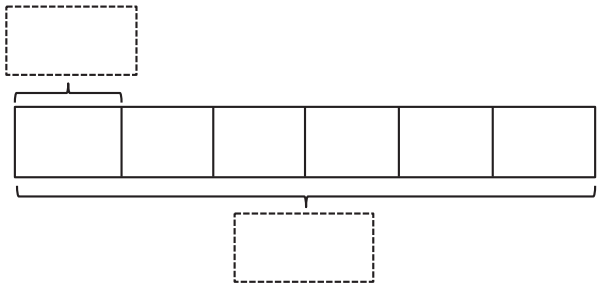

_____ × 4 = _____

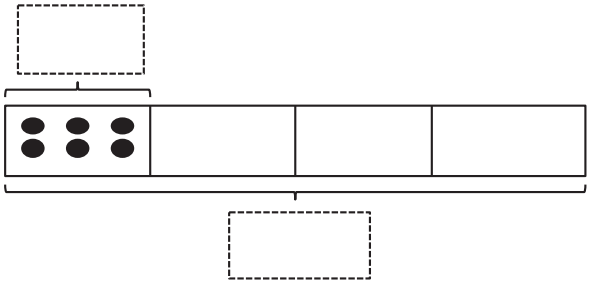

4 × _____ = _____

2. Seven clowns hold 4 balloons each at the fair. Draw and label a tape diagram to show the total number of balloons the clowns hold.

3. George swims 7 laps in the pool each day. How many laps does George swim after 4 days?

©2015 Great Minds. eureka-math.org

Name _____ Date _____

1. Label the array. Then, fill in the blanks below to make true number sentences.

a.

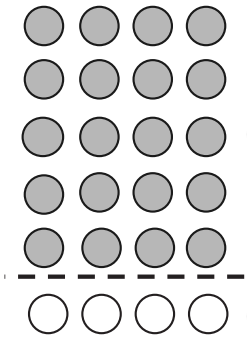

6 × 4 = _____

(5 × 4) = 20

(1 × 4) = _____

(6 × 4) = (5 × 4) + (1 × 4)

= 20 + _____

= _____

b.

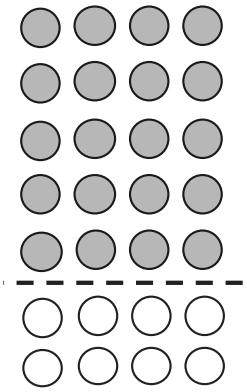

7 × 4 = _____

(5 × 4) = _____

(2 × 4) = _____

(7 × 4) = (5 × 4) + (2 × 4)

= _____ + _____

= 28

c.

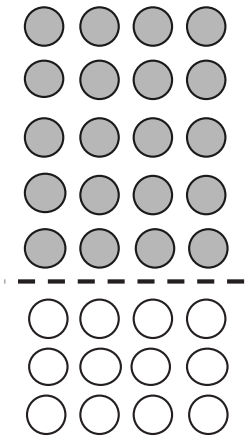

8 × 4 = _____

(5 × 4) = _____

(____ × 4) = _____

(8 × 4) = (5 × 4) + (____ × 4)

= _____ + _____

= _____

d.

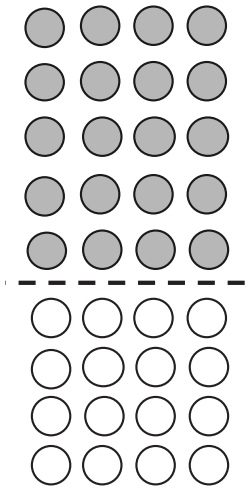

9 × 4 = _____

(5 × 4) = _____

(____ × 4) = _____

(9 × 4) = (5 × 4) + (____ × 4)

= _____ + _____

= _____

©2015 Great Minds. eureka-math.org

2.

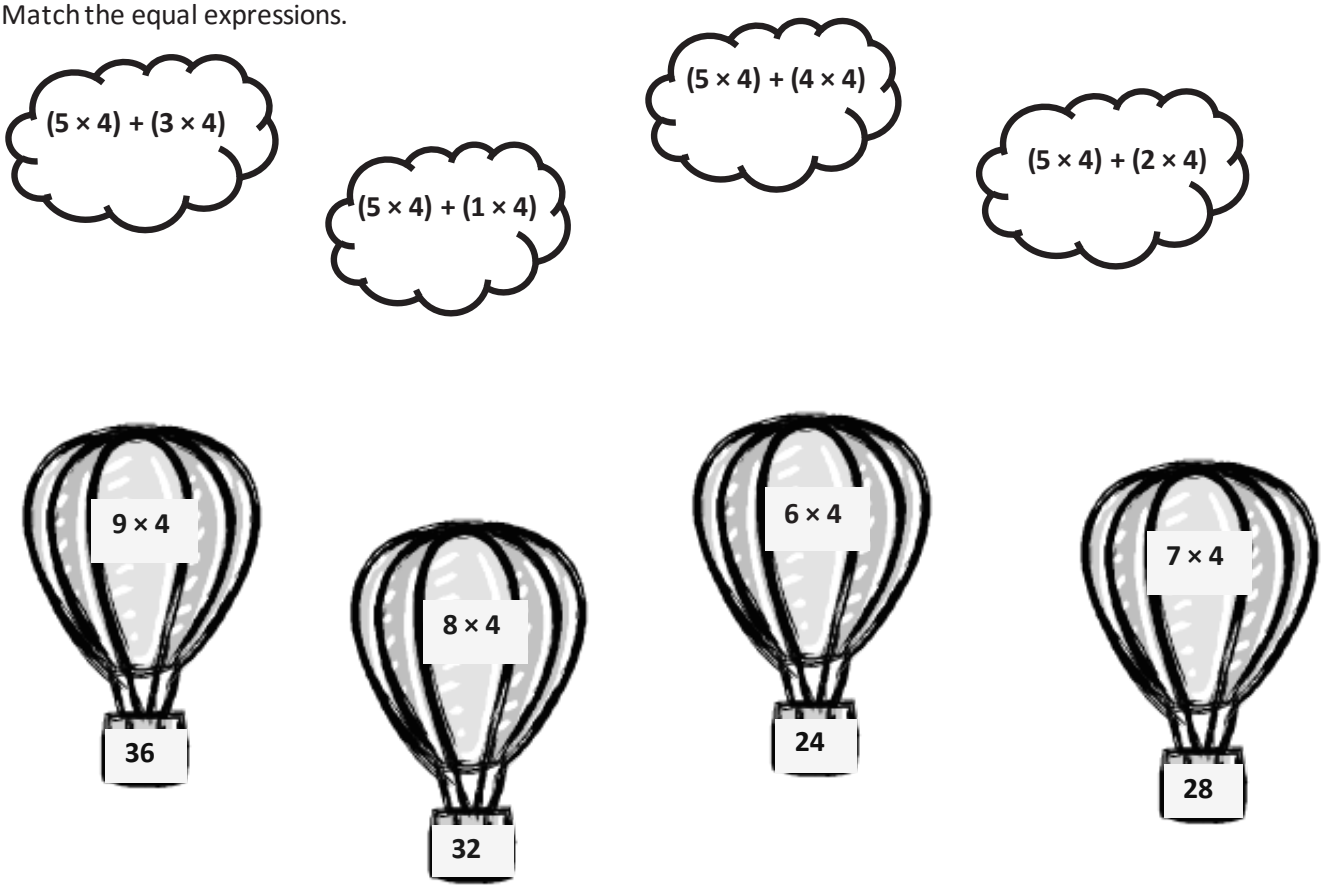

Match the equal expressions.

3.

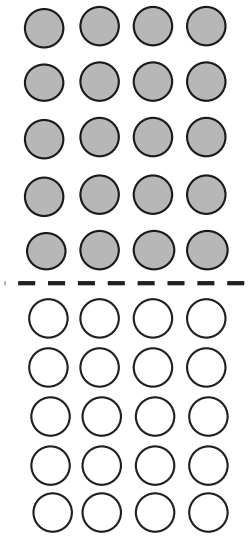

Nolan draws the array below to find the answer to the multiplication expression 10 × 4. He says, "10 × 4 is just double 5 × 4." Explain Nolan's strategy.

©2015 Great Minds. eureka-math.org

Name _____ Date _____

1. Label the array. Then, fill in the blanks below to make true number sentences.

a.

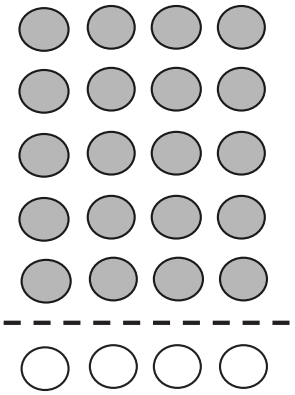

6 × 4 = _____

(5 × 4) = 20

(____ × 4) = _____

(6 × 4) = (5 × 4) + (____ × 4)

= 20 + _____

= _____

b.

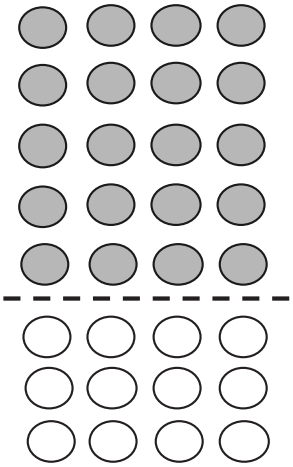

8 × 4 = _____

(5 × 4) = _____

(____ × 4) = _____

(8 × 4) = (5 × 4) + (____ × 4)

= _____ + _____

= _____

©2015 Great Minds. eureka-math.org

2.

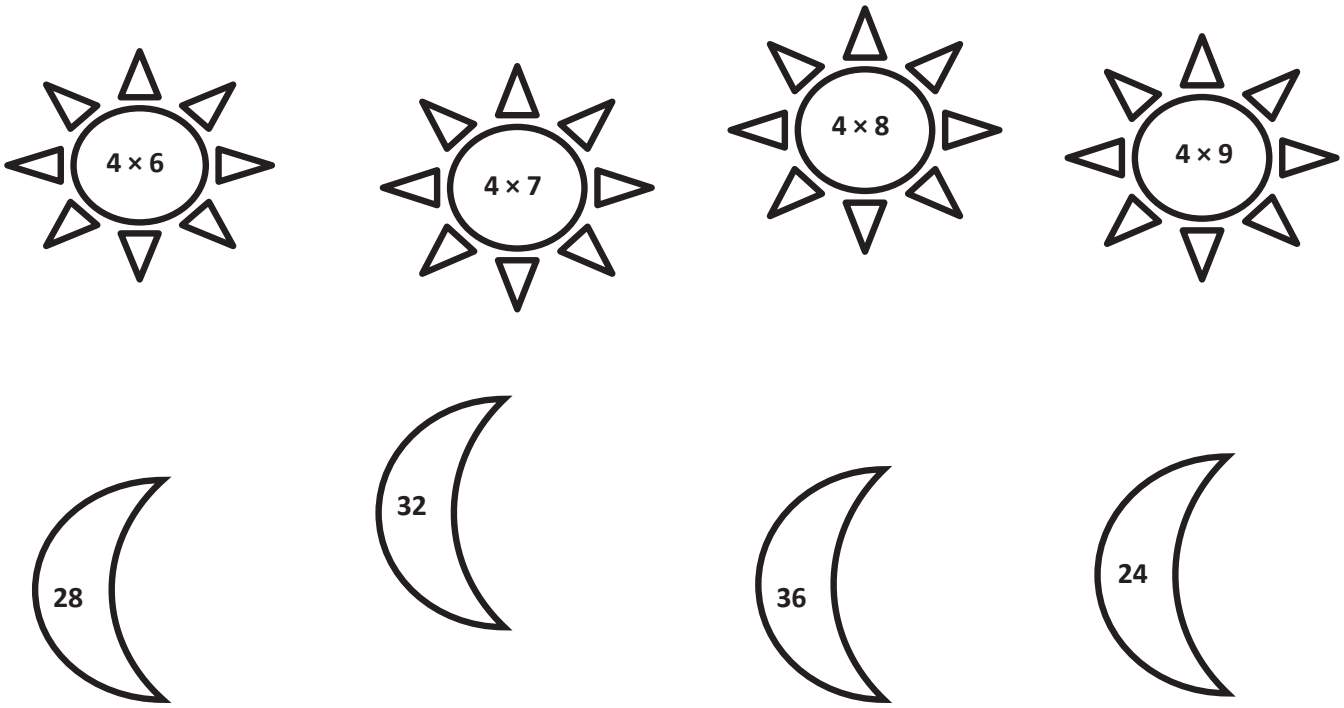

Match the multiplication expressions with their answers.

3.

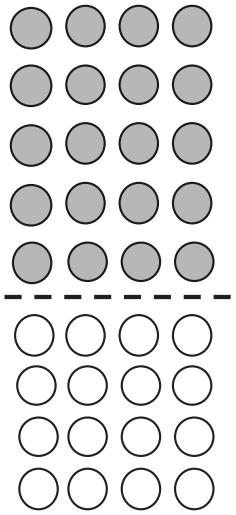

The array below shows one strategy for solving 9 × 4. Explain the strategy using your own words.

(5 × 4) = _____

(4 × 4) = _____

©2015 Great Minds. eureka-math.org

Name _____ Date _____

1.

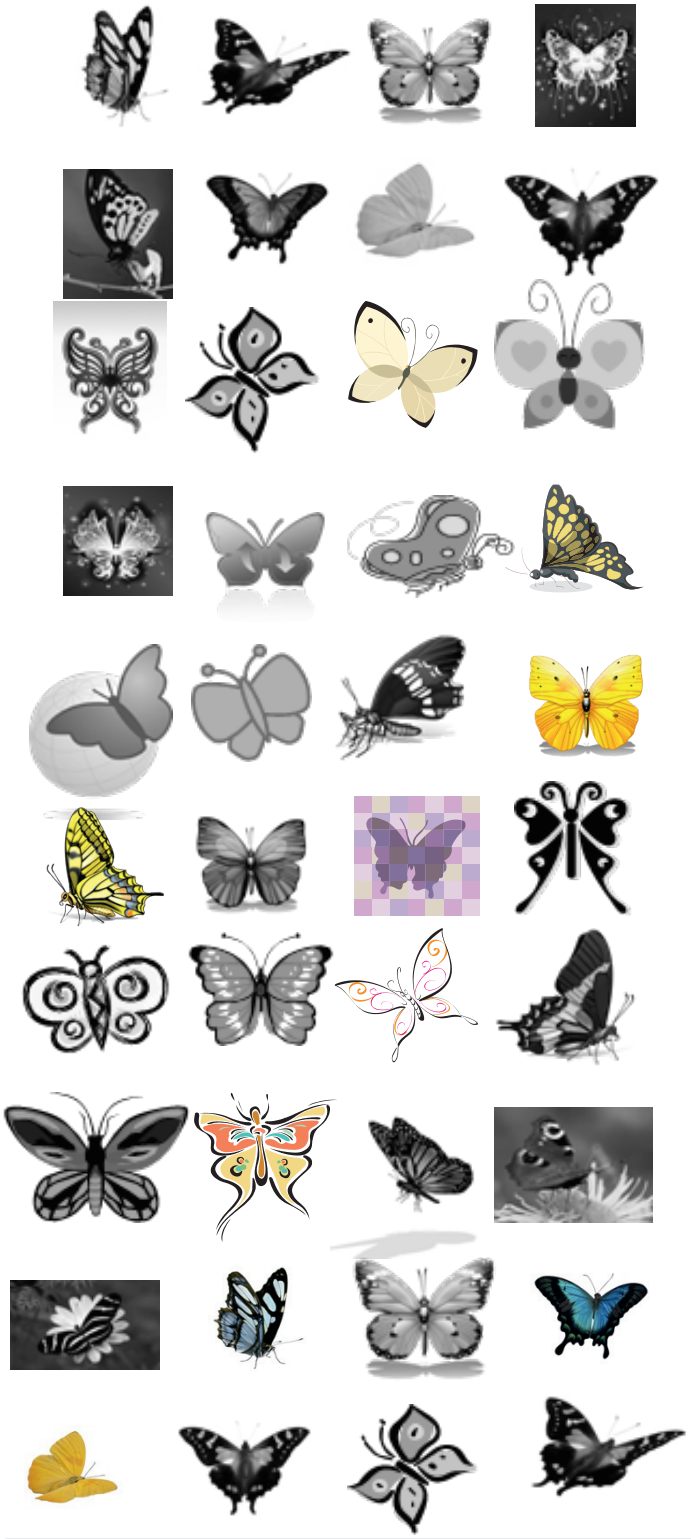

Use the array to complete the related equations.

$1 \times 4 =$ 4 $\qquad$ 4 $\div 4 = 1$

$2 \times 4 =$ _____ $\qquad$ _____ $\div 4 = 2$

_____ $\times 4 = 12$ $\qquad$ $12 \div 4 =$ _____

_____ $\times 4 = 16$ $\qquad$ $16 \div 4 =$ _____

_____ $\times$ _____ $= 20$ $\qquad$ $20 \div$ _____ $=$ _____

_____ $\times$ _____ $= 24$ $\qquad$ $24 \div$ _____ $=$ _____

_____ $\times 4 =$ _____ $\qquad$ _____ $\div 4 =$ _____

_____ $\times 4 =$ _____ $\qquad$ _____ $\div 4 =$ _____

_____ $\times$ _____ $=$ _____ $\qquad$ _____ $\div$ _____ $=$ _____

_____ $\times$ _____ $=$ _____ $\qquad$ _____ $\div$ _____ $=$ _____

©2015 Great Minds. eureka-math.org

2. The baker packs 36 bran muffins in boxes of 4. Draw and label a tape diagram to find the number of boxes he packs.

---

3. The waitress arranges 32 glasses into 4 equal rows. How many glasses are in each row?

---

4. Janet paid $28 for 4 notebooks. Each notebook costs the same amount. What is the cost of 2 notebooks?

©2015 Great Minds. eureka-math.org

Name _____ Date _____

1.

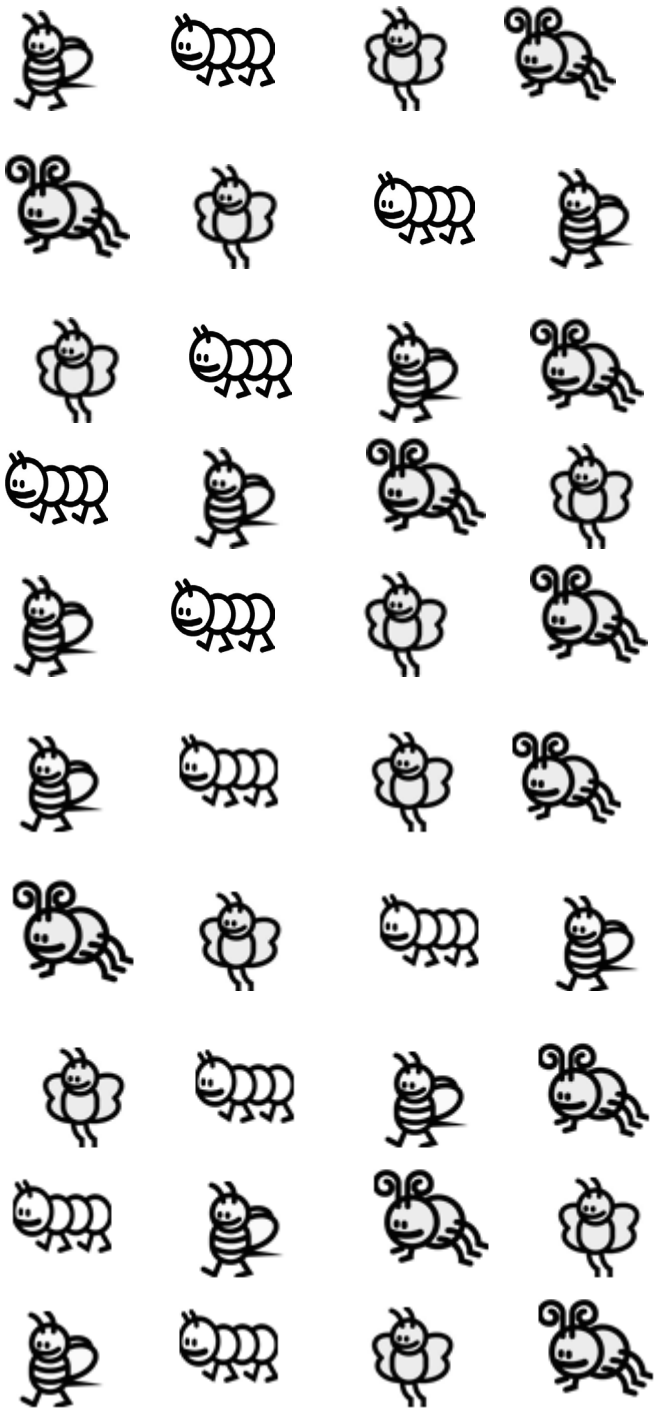

Use the array to complete the related equations.

1 × 4 = _____ _____ ÷ 4 = 1

2 × 4 = _____ _____ ÷ 4 = 2

_____ × 4 = 12 12 ÷ 4 = _____

_____ × 4 = 16 16 ÷ 4 = _____

_____ × _____ = 20 20 ÷ _____ = _____

_____ × _____ = 24 24 ÷ _____ = _____

_____ × 4 = _____ _____ ÷ 4 = _____

_____ × 4 = _____ _____ ÷ 4 = _____

_____ × _____ = _____ _____ ÷ _____ = _____

_____ × _____ = _____ _____ ÷ _____ = _____

©2015 Great Minds. eureka-math.org

2. The teacher puts 32 students into groups of 4. How many groups does she make? Draw and label a tape diagram to solve.

3. The store clerk arranges 24 toothbrushes into 4 equal rows. How many toothbrushes are in each row?

4. An art teacher has 40 paintbrushes. She divides them equally among her 4 students. She finds 8 more brushes and divides these equally among the students, as well. How many brushes does each student receive?

©2015 Great Minds. eureka-math.org

Name _____ Date _____

1.

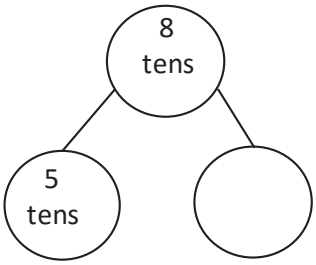

8 × 10 = _____

5 tens + _____ = 8 tens

(5 × 10) + (_____ × 10) = 8 × 10

50 + _____ = _____

8 × 10 = _____

2.

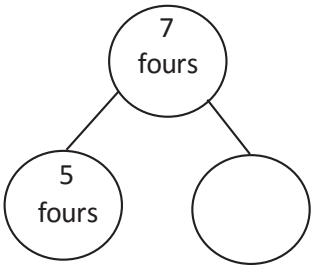

7 × 4 = _____

5 fours + _____ = 7 fours

(5 × 4) + (_____ × 4) = 7 × 4

20 + _____ = _____

7 × 4 = _____

3.

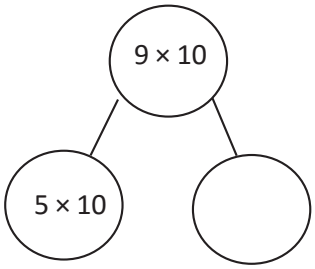

9 × 10 = _____

5 tens + _____ = 9 tens

(5 × 10) + (_____ × 10) = 9 × 10

_____ + _____ = _____

9 × 10 = _____

4.

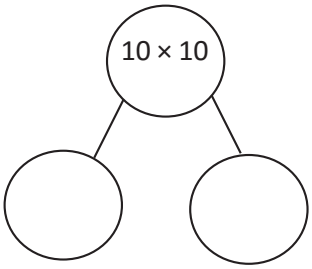

10 × 10 = _____

_____ + _____ = 10 tens

(_____ × 10) + (_____ × 10) = 10 × 10

_____ + _____ = _____

10 × 10 = _____

©2015 Great Minds. eureka-math.org

5. There are 7 teams in the soccer tournament. Ten children play on each team. How many children are playing in the tournament? Use the break apart and distribute strategy, and draw a number bond to solve.

There are _____ children playing in the tournament.

---

6. What is the total number of sides on 8 triangles?

---

7. There are 12 rows of bottled drinks in the vending machine. Each row has 10 bottles. How many bottles are in the vending machine?

©2015 Great Minds. eureka-math.org

Name _____ Date _____

1.

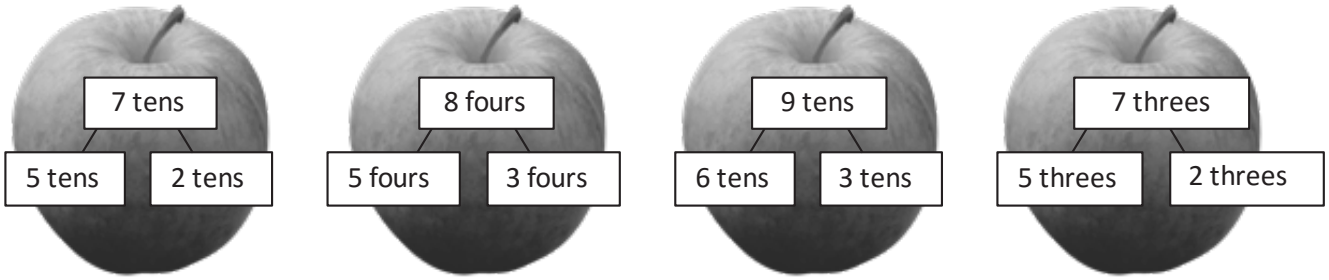

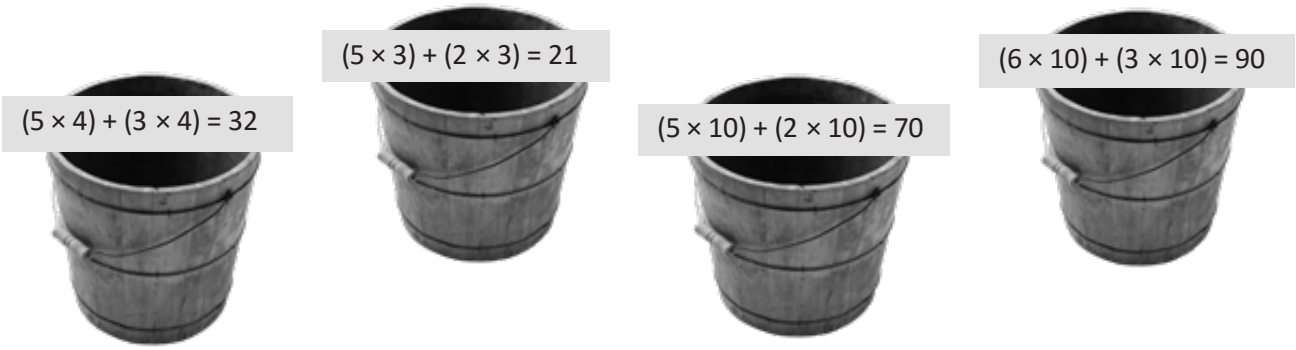

Match.

2.

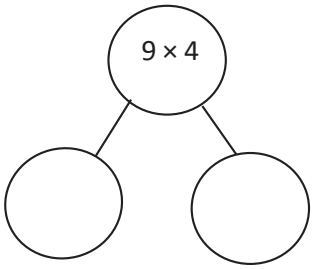

9 × 4 = _____

(_____ × 4) + (_____ × 4) = 9 × 4

_____ + _____ = _____

9 × 4 = _____

©2015 Great Minds. eureka-math.org

3. Lydia makes 10 pancakes. She tops each pancake with 4 blueberries. How many blueberries does Lydia use in all? Use the break apart and distribute strategy, and draw a number bond to solve.

Lydia uses _____ blueberries in all.

---

4. Steven solves 7 × 3 using the break apart and distribute strategy. Show an example of what Steven's work might look like below.

---

5. There are 7 days in 1 week. How many days are there in 10 weeks?

©2015 Great Minds. eureka-math.org

Name _____ Date _____

1. Label the array. Then, fill in the blanks to make true number sentences.

a.

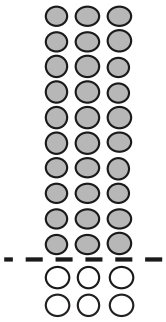

36 ÷ 3 = _____

(30 ÷ 3) = _____

(6 ÷ 3) = _____

(36 ÷ 3) = (30 ÷ 3) + (6 ÷ 3)

= 10 + _____

= 12

b.

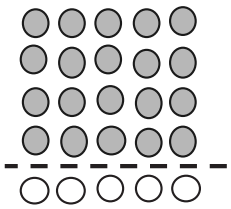

25 ÷ 5 = _____

(20 ÷ 5) = 4

(5 ÷ 5) = _____

(25 ÷ 5) = (20 ÷ 5) + (5 ÷ 5)

= 4 + _____

= _____

c.

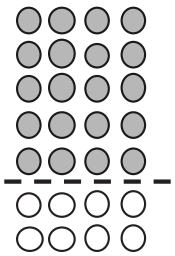

28 ÷ 4 = _____

(20 ÷ 4) = _____

(_____ ÷ 4) = _____

(28 ÷ 4) = (20 ÷ 4) + (_____ ÷ 4)

= _____ + _____

= _____

d.

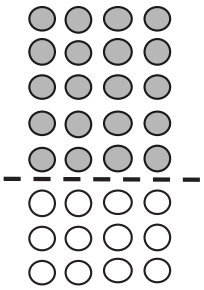

32 ÷ 4 = _____

(_____ ÷ 4) = _____

(_____ ÷ 4) = _____

(32 ÷ 4) = (_____ ÷ 4) + (_____ ÷ 4)

= _____ + _____

= _____

©2015 Great Minds. eureka-math.org

2.

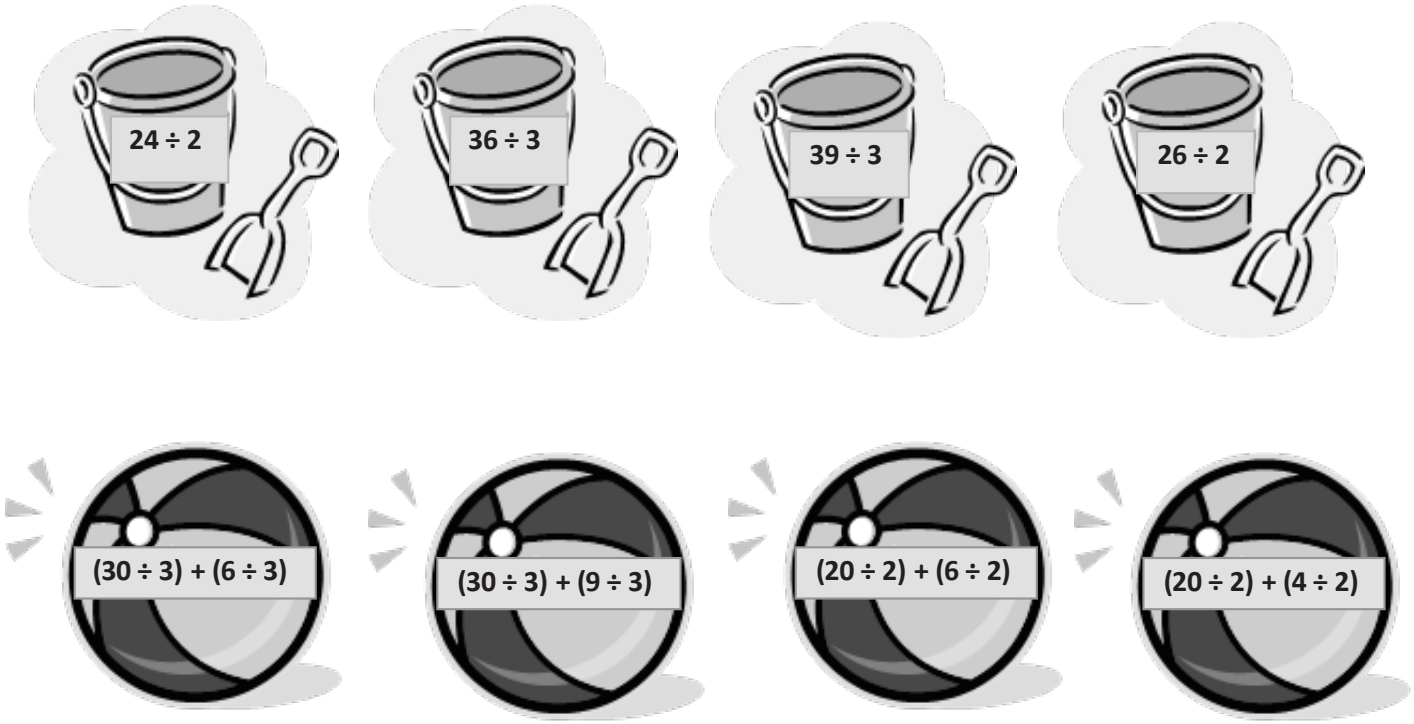

Match the equal expressions.

3.

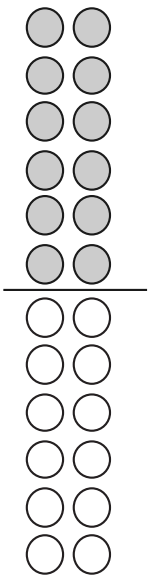

Nell draws the array below to find the answer to 24 ÷ 2. Explain Nell's strategy.

©2015 Great Minds. eureka-math.org

Name _____ Date _____

1. Label the array. Then, fill in the blanks to make true number sentences.

a.

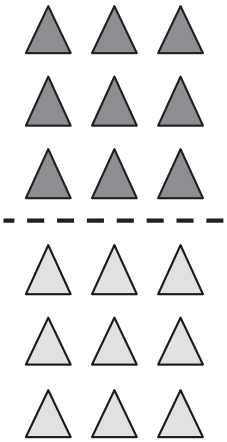

18 ÷ 3 = _____

(9 ÷ 3) = 3

(9 ÷ 3) = _____

(18 ÷ 3) = (9 ÷ 3) + (9 ÷ 3)

= 3 + _____

= 6

b.

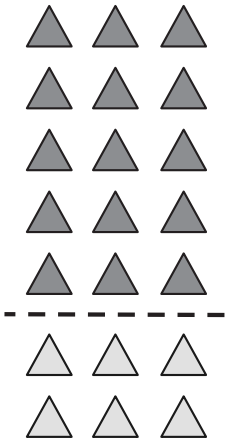

21 ÷ 3 = _____

(15 ÷ 3) = 5

(6 ÷ 3) = _____

(21 ÷ 3) = (15 ÷ 3) + (6 ÷ 3)

= 5 + _____

= _____

c.

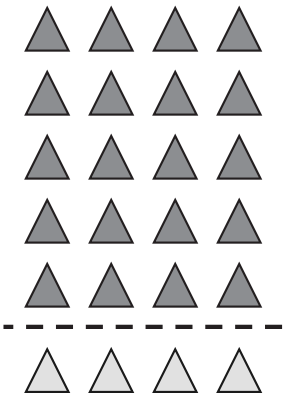

24 ÷ 4 = _____

(20 ÷ 4) = _____

(4 ÷ 4) = _____

(24 ÷ 4) = (20 ÷ 4) + (_____ ÷ 4)

= _____ + _____

= _____

d.

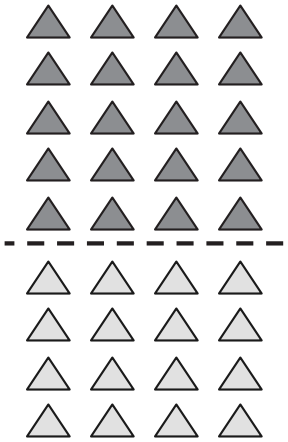

36 ÷ 4 = _____

(20 ÷ 4) = _____

(16 ÷ 4) = _____

(36 ÷ 4) = (____ ÷ 4) + (____ ÷ 4)

= _____ + _____

= _____

©2015 Great Minds. eureka-math.org

2.

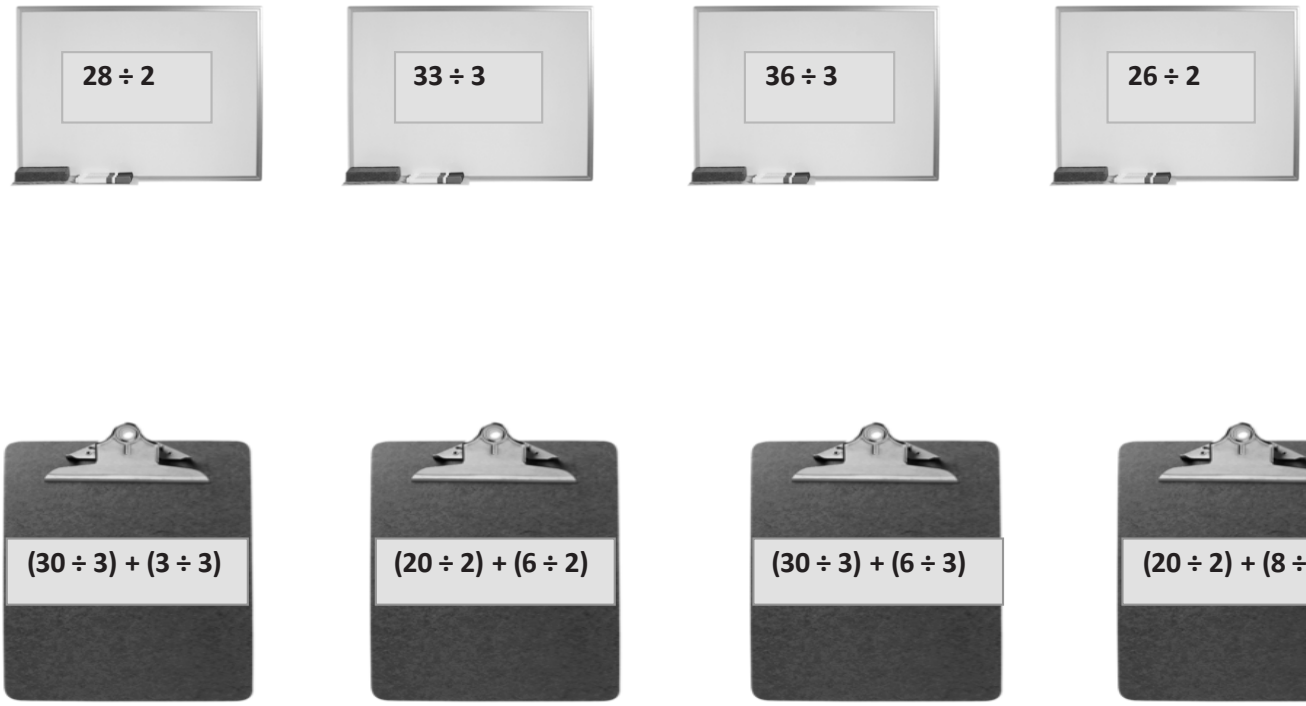

Match equal expressions.

3.

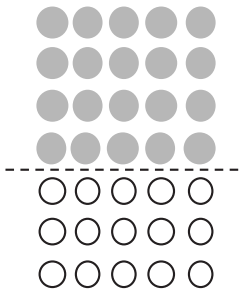

Alex draws the array below to find the answer to 35 ÷ 5. Explain Alex's strategy.

©2015 Great Minds. eureka-math.org

Name _____ Date _____

1.

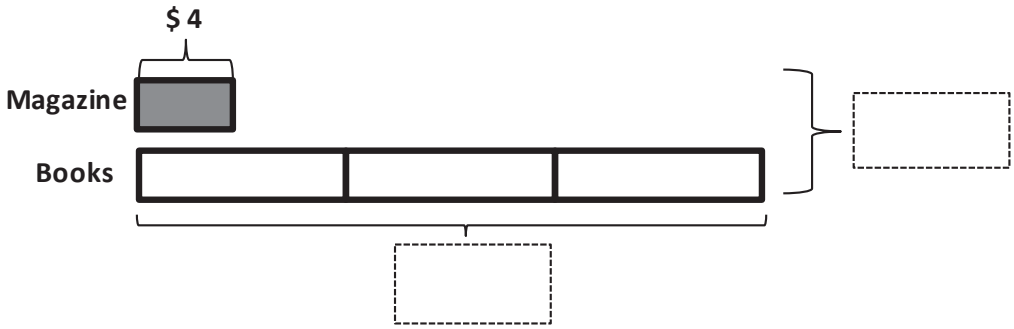

Ted buys 3 books and a magazine at the book store. Each book costs $8. A magazine costs $4.

a. What is the total cost of the books?

b. How much does Ted spend altogether?

2.

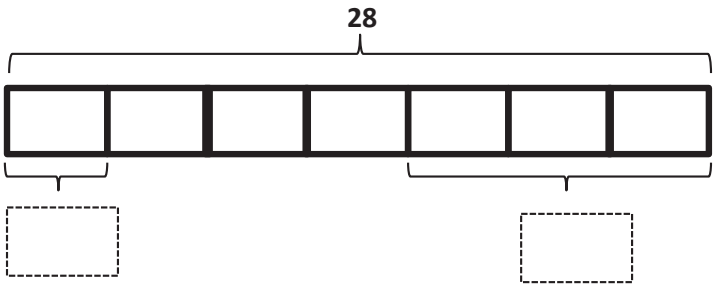

Seven children share 28 silly bands equally.

a. How many silly bands does each child get?

b. How many silly bands do 3 children get?

©2015 Great Minds. eureka-math.org

3. Eighteen cups are equally packed into 6 boxes. Two boxes of cups break. How many cups are unbroken?

4. There are 25 blue balloons and 15 red balloons at a party. Five children are given an equal number of each color balloon. How many blue and red balloons does each child get?

5. Twenty-seven pears are packed in bags of 3. Five bags of pears are sold. How many bags of pears are left?

©2015 Great Minds. eureka-math.org

Name _____ Date _____

1.

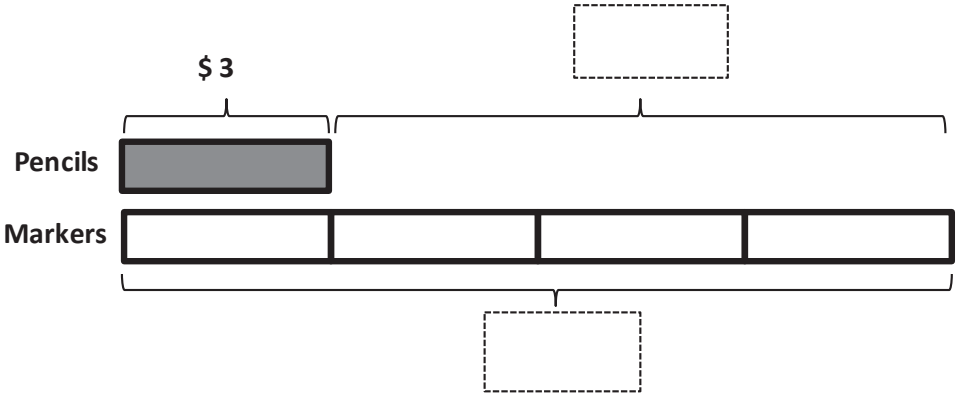

Jerry buys a pack of pencils that costs $3. David buys 4 sets of markers. Each set of markers also costs $3.

a. What is the total cost of the markers?

b. How much more does David spend on 4 sets of markers than Jerry spends on a pack of pencils?

2.

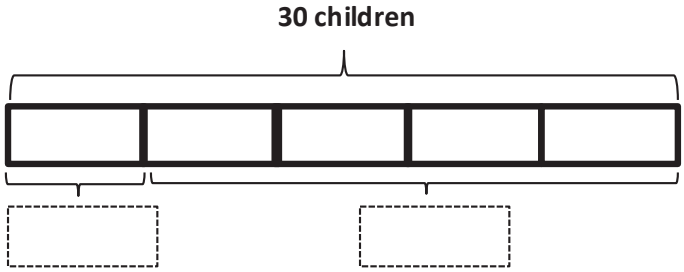

Thirty students are eating lunch at 5 tables. Each table has the same number of students.

a. How many students are sitting at each table?

b. How many students are sitting at 4 tables?

©2015 Great Minds. eureka-math.org

3. The teacher has 12 green stickers and 15 purple stickers. Three students are given an equal number of each color sticker. How many green and purple stickers does each student get?

4. Three friends go apple picking. They pick 13 apples on Saturday and 14 apples on Sunday. They share the apples equally. How many apples does each person get?

5. The store has 28 notebooks in packs of 4. Three packs of notebooks are sold. How many packs of notebooks are left?

©2015 Great Minds. eureka-math.org

Name _____ Date _____

1.

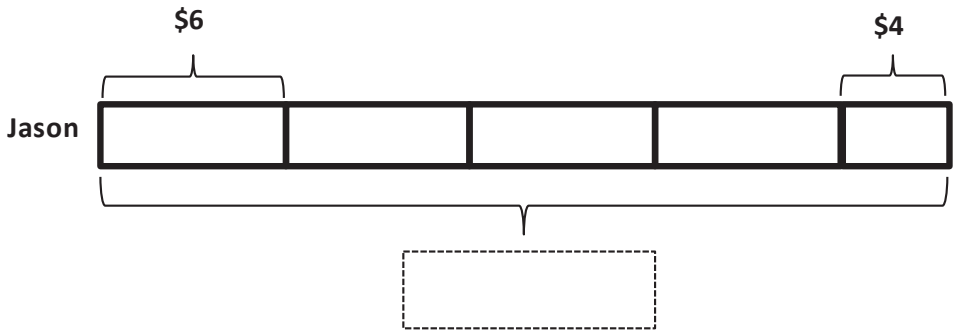

Jason earns $6 per week for doing all his chores. On the fifth week, he forgets to take out the trash, so he only earns $4. Write and solve an equation to show how much Jason earns in 5 weeks.

Jason earns _____.

2.

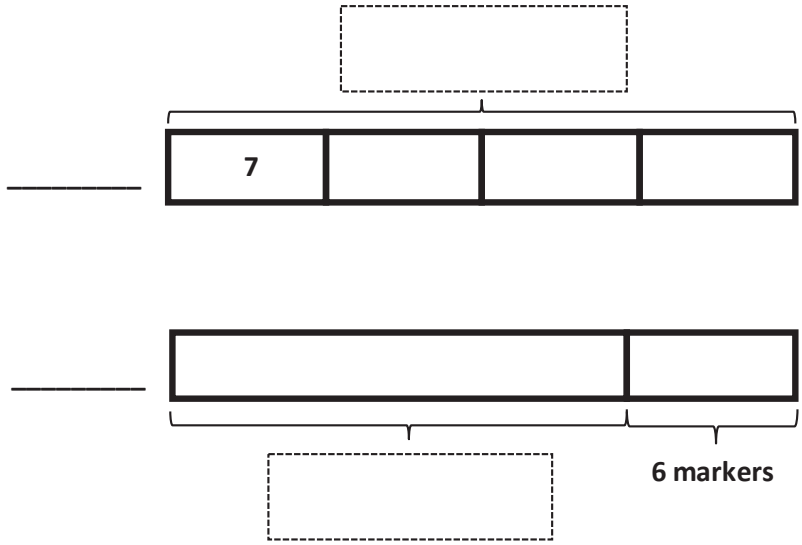

Miss Lianto orders 4 packs of 7 markers. After passing out 1 marker to each student in her class, she has 6 left. Label the tape diagram to find how many students are in Miss Lianto's class.

There are _____ students in Miss Lianto's class.

©2015 Great Minds. eureka-math.org

3. Orlando buys a box of 18 fruit snacks. Each box comes with an equal number of strawberry-, cherry-, and grape-flavored snacks. He eats all of the grape-flavored snacks. Draw and label a tape diagram to find how many fruit snacks he has left.

---

4. Eudora buys 21 meters of ribbon. She cuts the ribbon so that each piece measures 3 meters in length.

   a. How many pieces of ribbon does she have?

   b. If Eudora needs a total of 12 pieces of the shorter ribbon, how many more pieces of the shorter ribbon does she need?

©2015 Great Minds. eureka-math.org

Name _____ Date _____

1.

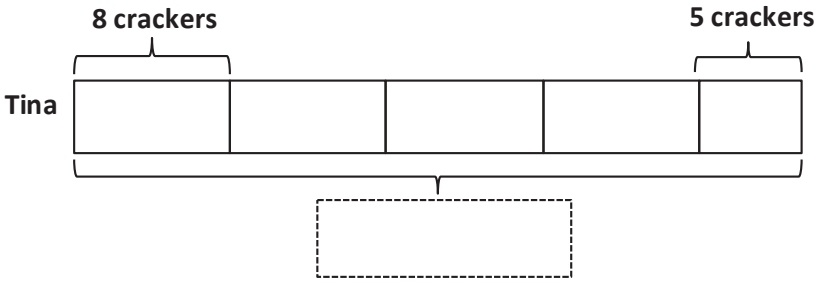

Tina eats 8 crackers for a snack each day at school. On Friday, she drops 3 and only eats 5. Write and solve an equation to show the total number of crackers Tina eats during the week.

Tina eats _____ crackers.

2.

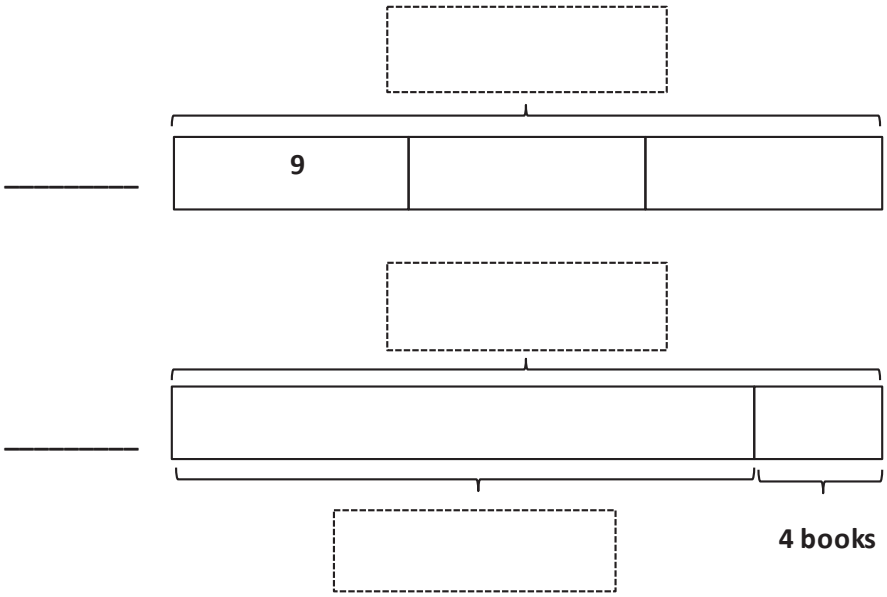

Ballio has a reading goal. He checks 3 boxes of 9 books out from the library. After finishing them, he realizes that he beat his goal by 4 books! Label the tape diagrams to find Ballio's reading goal.

Ballio's goal is to read _____ books.

©2015 Great Minds. eureka-math.org

3. Mr. Nguyen plants 24 trees around the neighborhood pond. He plants equal numbers of maple, pine, spruce, and birch trees. He waters the spruce and birch trees before it gets dark. How many trees does Mr. Nguyen still need to water? Draw and label a tape diagram.

---

4. Anna buys 24 seeds and plants 3 in each pot. She has 5 pots. How many more pots does Anna need to plant all of her seeds?

©2015 Great Minds. eureka-math.org